Name _____

Name That Polygon

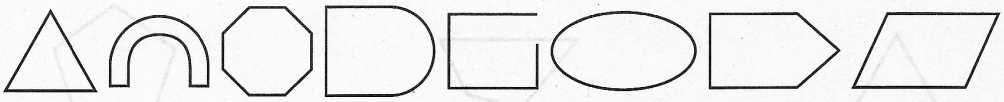

Sort and draw the shapes into two groups: shapes that are polygons and shapes that are not polygons.

Polygons	Not Polygons

1. Name the polygons above.

_____

_____

_____

_____

2. Draw a polygon that has six sides.

3. Write Math Can you draw a triangle that has 4 angles? **Explain.**

_____

_____

_____

© Houghton Mifflin Harcourt Publishing Company