CALIFORNIA

Science

Reading and Writing in Science

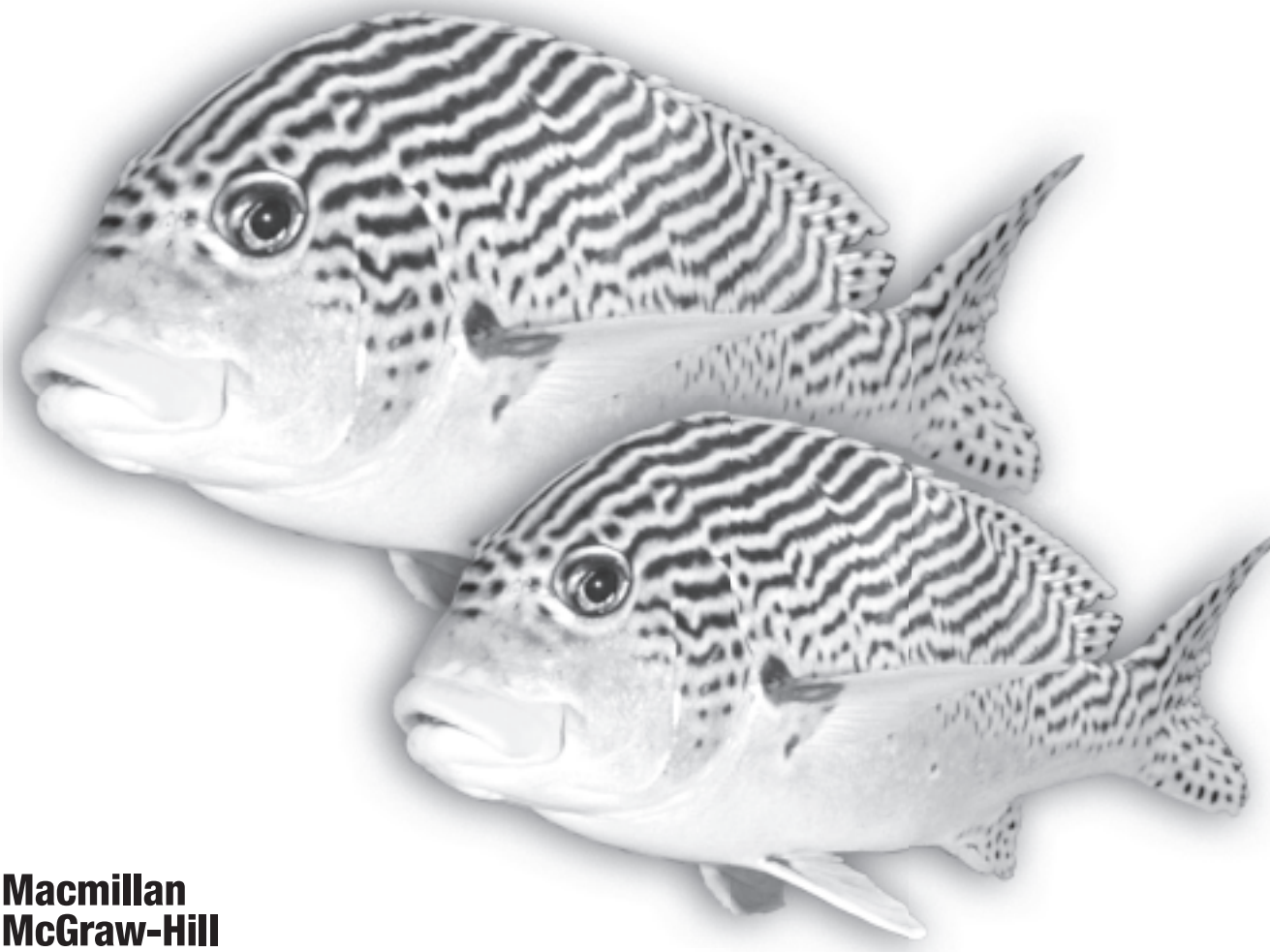

Mc Graw Hill
Macmillan
McGraw-Hill

Contents

Life Science

Chapter 1 Structure of Living Things 1
Chapter 2 Plant Structures and Functions 21
Chapter 3 Human Body Systems 41

Earth Science

Chapter 4 Earth's Water 71
Chapter 5 Earth's Weather 95
Chapter 6 The Solar System 123

Physical Science

Chapter 7 Types of Matter 143
Chapter 8 Changes in Matter 171

Cover: Gary Bell/oceanwideimages.com.

A

The McGraw·Hill Companies

Macmillan
McGraw-Hill

Published by Macmillan/McGraw-Hill, of McGraw-Hill Education, a division of The McGraw-Hill Companies, Inc.,
Two Penn Plaza, New York, New York 10121.

Copyright © by Macmillan/McGraw-Hill. All rights reserved. No part of this publication may be reproduced or disbributed in any form or by any means, or stored in a database or retrieval system, without the prior written consent of The McGraw-Hill Companies, Inc., including, but not limited to, network storage or transmission, or broadcast for distance learning.

Printed in the United States of America

1 2 3 4 5 6 7 8 9 005 09 08 07 06

Contents

LIFE SCIENCE

CHAPTER 1
Structure of Living Things

Chapter Concept Map 1
Chapter Literature 2

Lesson 1 Lesson Outline 3
Lesson Vocabulary 5
Cloze Test 6

Lesson 2 Lesson Outline 7
Lesson Vocabulary 9
Cloze Test 10

Lesson 3 Lesson Outline 11
Lesson Vocabulary 13
Cloze Test 14

Chapter 1 Vocabulary 19

CHAPTER 2
Plant Structures and Functions

Chapter Concept Map 21
Chapter Literature 22

Lesson 1 Lesson Outline 23
Lesson Vocabulary 25
Cloze Test 26

Lesson 2 Lesson Outline 27
Lesson Vocabulary 29
Cloze Test 30

Lesson 3 Lesson Outline 31
Lesson Vocabulary 33
Cloze Test 34

Chapter 2 Vocabulary 39

© Macmillan/McGraw-Hill

Contents

CHAPTER 3
Human Body Systems

Chapter Concept Map 41
Chapter Literature 42

Lesson 1 Lesson Outline 43
Lesson Vocabulary 45
Cloze Test 46

Lesson 2 Lesson Outline 47
Lesson Vocabulary 49
Cloze Test 50

Lesson 3 Lesson Outline 53
Lesson Vocabulary 55
Cloze Test 56

Lesson 4 Lesson Outline 57
Lesson Vocabulary 59
Cloze Test 60

Lesson 5 Lesson Outline 63
Lesson Vocabulary 65
Cloze Test 66

Chapter 3 Vocabulary 69

© Macmillan/McGraw-Hill

Contents

EARTH SCIENCE

CHAPTER 4
Earth's Water

Chapter Concept Map 71
Chapter Literature 72

Lesson 1 Lesson Outline 73
Lesson Vocabulary 75
Cloze Test 76

Lesson 2 Lesson Outline 77
Lesson Vocabulary 79
Cloze Test 80

Lesson 3 Lesson Outline 81
Lesson Vocabulary 83
Cloze Test 84

Lesson 4 Lesson Outline 87
Lesson Vocabulary 89
Cloze Test 90

Chapter 4 Vocabulary 93

CHAPTER 5
Earth's Weather

Chapter Concept Map 95
Chapter Literature 96

Lesson 1 Lesson Outline 97
Lesson Vocabulary 99
Cloze Test 100

Lesson 2 Lesson Outline 101
Lesson Vocabulary 103
Cloze Test 104

© Macmillan/McGraw-Hill

Contents

Lesson 3 Lesson Outline 105
Lesson Vocabulary 107
Cloze Test 108

Lesson 4 Lesson Outline 109
Lesson Vocabulary 111
Cloze Test 112

Lesson 5 Lesson Outline 115
Lesson Vocabulary 117
Cloze Test 118

Chapter 5 Vocabulary 121

CHAPTER 6
The Solar System

Chapter Concept Map 123
Chapter Literature 124

Lesson 1 Lesson Outline 125
Lesson Vocabulary 127
Cloze Test 128

Lesson 2 Lesson Outline 129
Lesson Vocabulary 131
Cloze Test 132

Lesson 3 Lesson Outline 133
Lesson Vocabulary 135
Cloze Test 136

Chapter 6 Vocabulary 141

© Macmillan/McGraw-Hill

Contents

PHYSICAL SCIENCE

CHAPTER 7
Types of Matter

Chapter Concept Map 143
Chapter Literature 144

Lesson 1 Lesson Outline 145
Lesson Vocabulary 147
Cloze Test 148

Lesson 2 Lesson Outline 149
Lesson Vocabulary 151
Cloze Test 152

Lesson 3 Lesson Outline 153
Lesson Vocabulary 155
Cloze Test 156

Lesson 4 Lesson Outline 159
Lesson Vocabulary 161
Cloze Test 162

Lesson 5 Lesson Outline 165
Lesson Vocabulary 167
Cloze Test 168

Chapter 7 Vocabulary 169

© Macmillan/McGraw-Hill

Contents

CHAPTER 8
Changes in Matter

Chapter Concept Map 171
Chapter Literature 172

Lesson 1 Lesson Outline 173
Lesson Vocabulary 175
Cloze Test 176

Lesson 2 Lesson Outline 177
Lesson Vocabulary 179
Cloze Test 180

Lesson 3 Lesson Outline 181
Lesson Vocabulary 183
Cloze Test 184

Chapter 8 Vocabulary 189

© Macmillan/McGraw-Hill

Name _____ Date _____

CHAPTER LEVEL
Concept Map

Structure of Living Things

Complete the concept map with the information you learned about the structure of living things.

Unicellular

_____
_____
_____

Multicellular

_____
_____
_____

Bacteria

ancient

_____
_____
_____
_____
_____
_____

true

_____
_____
_____
_____
_____
_____

Protists

animal-like

_____
_____
_____
_____

plant-like

_____
_____
_____
_____

fungi-like

_____
_____
_____

Plants

vascular

_____
_____
_____
_____

nonvascular

_____
_____
_____
_____

Animals

vertebrates

_____
_____
_____
_____

invertebrates

_____
_____
_____
_____

Fungus

_____
_____
_____

© Macmillan/McGraw-Hill

Name _____ Date _____

Cancer-Sniffing Canines

Read the Literature feature in your textbook.

Write About It

Response to Literature In this article, you learned that dogs are being used to detect cancer. Write a letter to the editor of your local newspaper. State your position about using dogs for research. Include convincing evidence that backs up your position.

© Macmillan/McGraw-Hill

Name _____ Date _____ **Outline**

Cells

Use your textbook to help you fill in the blanks.

What are plants and animals made of?

1. Plants, animals, and all living things are made of _____ .
2. A cell is the _____ of a living thing that can carry out the basic processes of life.
3. The cells of _____ are not the same as animal cells.
4. Plants need something in their cells to provide _____ .
5. Plant leaf cells produce _____ for the plant.
6. Animals have to eat other living things to get _____ .

What are the organelles in animal cells?

7. The _____ is a layer around the outside of the cell.
8. Cytoplasm supports all of the _____ inside the cell.
9. The _____ controls all of the activity in the cell.
10. Mitochondria turn food into _____ for the cell to use.
11. The _____ store water, food, and wastes.

© Macmillan/McGraw-Hill

Name _____ Date _____

What are the organelles in plant cells?

12. The _____ is an additional layer around the outside of plant cells.

13. The large central vacuoles of plant cells provide support by _____ .

14. Organelles in plant cells that turn energy from sunlight into food are called _____ .

15. A green chemical called _____ makes chloroplasts green.

How can cells be seen?

16. A(n) _____ must be used to see cells.

Summarize the Main Idea

17. What are both plants and animals made of?

_____

_____

_____

_____

_____

_____

_____

_____

_____

© Macmillan/McGraw-Hill

Name _____ Date _____

Vocabulary

Cells

a. cell	**d.** nucleus	**g.** cell wall
b. cell membrane	**e.** mitochrondria	**h.** chloroplasts
c. cytoplasm	**f.** vacuoles	**i.** microscope

Fill in the blank.

1. _____ A(n) organelle that controls all of the activity of the cell.

2. _____ Organelles that store water, food, and wastes.

3. _____ An instrument that magnifies objects.

4. _____ The smallest unit of a living thing that can carry out the basic processes of life.

5. _____ An additional layer around plant cells that provides extra support.

6. _____ Organelles that break down food and turn it into energy for the cell to use.

7. _____ A layer around the outside of the cell.

8. _____ Green organelles in plant cells that turn energy from sunlight into food.

9. _____ A gel-like substance that supports all of the organelles inside the cell membrane.

© Macmillan/McGraw-Hill

Cloze Test

Name _____ Date _____

Cells

cells	chlorophyll	microscope	sunlight
cell membrane	chloroplasts	mitochondria	vacuoles
cell wall	cytoplasm	nucleus	

Fill in the blanks.

Plants and animals are living things. All plants and animals are made of _____ . The _____ is a layer around the outside of all cells. Plant cells have an additional layer called the _____ that provides extra support. _____ is a gel-like substance inside the cell membrane. All activity in the cell is controlled by the _____ . _____ break down food and turn it into energy for the cell to use. Water, food, and wastes are stored in the _____ of the cell. A green chemical called _____ is in the _____ of plant cells. Plant cells turn energy from _____ into food. People didn't know that cells existed until they could see them under a _____ .

© Macmillan/McGraw-Hill

Name _____ Date _____ **Outline**

From Cells to Organisms

Use your textbook to help you fill in the blanks.

How are living things organized?

1. An individual living thing is called a(n) _____ .
2. _____ organisms have only one cell.
3. _____ organisms have many different kinds of cells.
4. In multicellular organisms, the cells _____ to take care of different functions of the organism.

How do cells work together?

5. A group of similar cells called a(n) _____ work together to do the same job in an organism.
6. Muscle tissue can be found in a(n) _____ body.
7. The flesh of fruits is an example of tissue found in _____ .
8. Different tissues working together form a(n) _____ .
9. The lungs, heart, and stomach are examples of organs found in _____ .

© Macmillan/McGraw-Hill

Name _____ Date _____

What are some plant and animal organ systems?

10. The _____ are the main organ in the root system.

11. Plants also have systems for _____ materials.

12. The salamander has an organ system that breaks down food for _____ .

13. The _____ , muscles, and brain are part of the organ systems that control movement and responses.

14. The heart is part of the organ system that _____ blood and other materials.

Summarize the Main Idea

15. How are cells organized in multicellular organisms?

_____

_____

_____

_____

_____

_____

_____

_____

_____

_____

_____

_____

_____

© Macmillan/McGraw-Hill

Name _____ Date _____

Vocabulary

From Cells to Organisms

a. unicellular	**c.** multicellular	**e.** organ
b. organism	**d.** tissue	**f.** organ system

Fill in the blank.

1. _____ A group of organs that work together to do a certain job.

2. _____ A group of similar cells that do the same job in an organism.

3. _____ One-celled organisms that can carry out all of the processes of life.

4. _____ Made up of tissues of different kinds that come together to do a particular job.

5. _____ Organisms that are made of many different kinds of cells.

6. _____ An individual living thing.

© Macmillan/McGraw-Hill

Cloze Test

Name _____ Date _____

From Cells to Organisms

organisms	multicellular	cells	growth
organ	respiration	tissue	
organ system	response	unicellular	

Fill in the blanks.

Individual living things are called _____ . _____ are the smallest units that can carry out basic life processes. _____ organisms carry out all of the life processes within a single cell. In _____ organisms, different kinds of cells work together to carry out its life processes. The ability to increase in size is a life process called _____ . _____ is the ability to react to changes in surroundings. The ability to use oxygen to break down food into energy is called _____ . A(n) _____ consists of a group of similar cells that do the same job. Tissues combine to make up a(n) _____ . A(n) _____ is a group of organs that work together to do a certain job. Organ systems in the body include the muscular, skeletal, and nervous systems.

© Macmillan/McGraw-Hill

Name _____ Date _____ **Outline**

Diversity of Organisms

Use your textbook to help you fill in the blanks.

How are living things grouped together?

1. Classifying organisms shows which organisms are most _____ to one another.
2. In one classification system, the broadest group into which organisms are classifed is the _____ .
3. A kingdom is divided into smaller groups. Organisms in smaller groups are _____ .

What do animals have in common?

4. All animals (1) have to get energy from eating other things and (2) are _____ .
5. An animal that has a backbone is called a(n) _____ .

What do plants have in common?

6. All of the organisms in the plant kingdom produce their own _____ .
7. The two major groups of the plant kingdom are vascular and _____ plants.

What are fungi?

8. A fungus absorbs food from decaying or dead organisms in its environment because it cannot _____ .

© Macmillan/McGraw-Hill

Name _____ Date _____

What are bacteria?

9. _____ are simple, tiny unicellular organisms that do not have a distinct nucleus.

10. Bacteria are classified into two kingdoms called "ancient bacteria" and _____ .

What are protists?

11. All protists have a distinct _____ in their cells and they lack _____ .

Plant-like Protists

12. Plant-like protists contain colored chemicals that they use to produce their own _____ .

13. An example of a plant-like protist is _____ .

Animal-like Protists

14. Animal-like protists eat food by absorbing it into their cells through their _____ .

Fungi-like Protists

15. These protists act like fungi and get their food by breaking down _____ .

Summarize the Main Idea

16. How are classification systems used to group living things?

_____

_____

_____

_____

_____

© Macmillan/McGraw-Hill

Name _____ Date _____

Vocabulary

Diversity of Organisms

a. vertebrate	**d.** protist	**g.** invertebrate
b. nonvascular	**e.** bacteria	**h.** vascular
c. fungus	**f.** kingdom	

Fill in the blank.

1. _____ The broadest group of classification.

2. _____ An animal that has a backbone.

3. _____ An animal without a backbone.

4. _____ Plants with tubes that transport food and water.

5. _____ Plants that transport water and other substances directly from the ground into their cells.

6. _____ A unicellular or multicellular organism that absorbs food from dead or decaying organisms in its environment.

7. _____ Simple, tiny unicellular organisms with cell membranes and cytoplasm but no distinct nuclei.

8. _____ A unicellular or multicellular organism with a distinct nucleus that does not have specialized tissues.

© Macmillan/McGraw-Hill

Cloze Test

Name _____ Date _____

Diversity of Organisms

bacteria	kingdom	similarities
food	nonvascular	vascular
invertebrates	protists	vertebrates

Fill in the blanks.

Scientists have created classification systems that put organisms into groups. When scientists classify organisms, they put them into groups based on shared _____ . In one widely used classification system, the broadest group is a(n) _____ . In the animal kingdom, _____ have backbones, but _____ do not. The plant kingdom also divides into two groups. These are _____ and _____ . Fungi cannot make _____ , so they absorb it from dead or decaying organisms in the environment. Ancient _____ are the oldest living organisms on earth. _____ can be plant-like, animal-like, or fungi-like. Most of these organisms live in the water.

© Macmillan/McGraw-Hill

Name _____ Date _____

Reading

Meet Angelique Corthals

Read the Reading in Science feature in your textbook.

Write About It

Summarize Make a chart that tells the steps for preserving cells. Use your chart to write a summary of the process Angelique uses to freeze cells from organisms.

Steps for Preserving Cells
1.
2.
3.
4.

© Macmillan/McGraw-Hill

Name _____ Date _____

Now summarize, in your own words, what the reading detailed about the steps Angelique uses to preserve cells.

© Macmillan/McGraw-Hill

Name _____ Date _____ **Writing**

A Tale of Two Animals

Read the Writing in Science feature in your textbook.

Write About It

Fictional Writing Choose two other organisms that are very different from each other. Write a fictional narrative in which these two organisms are in conflict.

Planning and Organization

Cyndi started her story by introducing one of her two main characters: Gila Monster. Here are five sentences that she wrote. Put them in chronological order. Write 1 by the event that comes first, 2 by the event that comes second, and so on. The last event should be numbered 5.

1. Then Gila Monster seized a small jackrabbit. _____
2. Gila Monster stuck out his long, sensitive tongue to sense for prey. _____
3. Now that warm weather had come, Gila Monster spent his nights searching for small mammals, birds, and prey. _____
4. Gila Monster sunk his teeth into the rabbit and started to chew, sending his poisonous venom into the rabbit. _____
5. During the winter, Gila Monster did not need to find much food, because of all the fat stored in his tail. _____

Getting Ideas

Cyndi chose to center the plot for her story on a conflict between Gila Monster and Tarantula. Think about the similarities and differences of your two characters. How do they bring the characters into conflict? What events might occur that will resolve this conflict? Use the chart on the following page to plan your story.

© Macmillan/McGraw-Hill

Name _____ Date _____

Characters/Setting	Conflict
_____	_____

Event 1	Event 2	Event 3/Resolution
_____	_____	_____
_____	_____	_____
_____	_____	_____

Now write your short story on a separate sheet of paper. Describe the setting, introduce the characters, set up the conflict, and show the events that lead to the resolution.

Revising and Proofreading

Cyndi chose to use dialogue in her story. Here is a passage from her story. Proofread it. Correct any punctuation and capitalization problems.

After eating, Gila Monster said I think I will curl up and sleep by that big rock. He added then I'll hunt again when night falls.

Who's invading my home hissed Tarantula from under the rock? He said to himself doesn't everyone know that I like to live alone?

Then the three-inch spider crept out from under the rock, saw the two-foot-long lizard, and said well I guess I won't be able to wrap him in a ball of silk and save him for a later meal!

Now revise and proofread your own story. Ask yourself:

- Have I created two characters that are very different from each other?
- Have I provided a sequence of events that leads to a believable resolution of the conflict?
- Have I corrected any grammar problems?
- Have I corrected any errors in spelling, punctuation, and capitalization?

© Macmillan/McGraw-Hill

Name _____ Date _____

CHAPTER LEVEL
Vocabulary

Structure of Living Things

Choose the letter of the best answer.

1. One widely accepted classification system divides living things into six

a. cells. **b.** kingdoms. **c.** organs. **d.** vertebrates.

2. The part of a cell that controls all of its activity is the

a. cell wall. **b.** cytoplasm. **c.** nucleus. **d.** vacuole.

3. Structures in plant cells that turn energy from sunlight into food are called

a. chloroplasts. **b.** cell walls. **c.** cytoplasm. **d.** mitochondria.

4. An individual living thing is a(n)

a. nucleus. **b.** invertebrate. **c.** organism. **d.** vertebrate.

5. An animal that has a backbone is called a(n)

a. bacterium. **b.** invertebrate. **c.** protist. **d.** vertebrate.

6. The smallest unit of a living thing that carries out basic life processes is a(n)

a. cell. **c.** cell wall.

b. cell membrane. **d.** chloroplast.

7. In living things, tissues of different kinds come together to make up a(n)

a. organ. **b.** organism. **c.** organ system. **d.** tissue.

8. The outside layer that controls what moves in and out of the cell is its

a. cell membrane **c.** cytoplasm

b. tissue **d.** nucleus

© Macmillan/McGraw-Hill

Name _____ Date _____

Choose the letter of the best answer.

9. What cell parts break down food and turn it into energy for the cell to use?

a. cytoplasm **c.** nucleus

b. mitochondria **d.** vacuole

10. Structures in cells that store water, food, and wastes are called

a. chloroplasts. **b.** cytoplasm. **c.** mitochondria. **d.** vacuoles.

11. Organisms that are made of many different kinds of cells are called

a. invertebrate. **b.** multicellular. **c.** unicellular. **d.** vertebrate.

12. Unicellular organisms that have cytoplasm, but no distinct nucleus are

a. bacteria. **b.** fungi. **c.** plants. **d.** protists.

13. The gel-like substance in a cell that supports all of the cell structures is the

a. cell wall. **b.** chloroplast. **c.** cytoplasm. **d.** mitochondria.

14. A one-celled organism is

a. monocellular. **b.** multicellular. **c.** single cellular. **d.** unicellular.

15. Plants that do not have tubes to transport water and food are

a. multivascular. **b.** invascular. **c.** nonvascular. **d.** vascular.

16. A group of organs that work together to do a certain job are a(n)

a. organ. **b.** organ system. **c.** structure. **d.** tissue.

17. An animal without a backbone is called a(n)

a. invertebrate. **c.** unicellular.

b. nonvascular. **d.** vertebrate.

© Macmillan/McGraw-Hill

Name _____ Date _____

CHAPTER LEVEL
Concept Map

Plant Structures and Functions

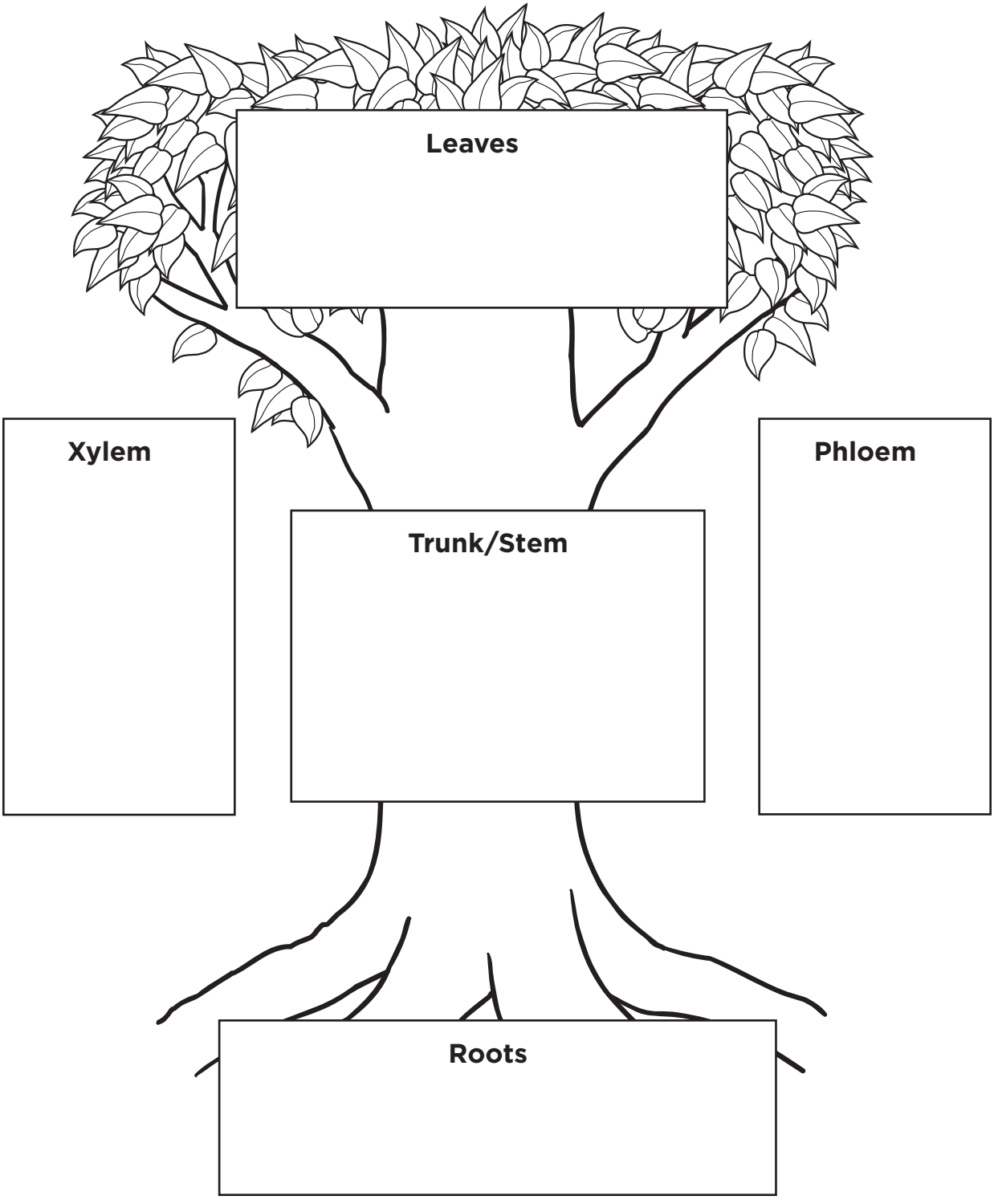

Complete the concept map with the information you learned about plant structures and functions.

© Macmillan/McGraw-Hill

Name _____ Date _____

Branches

Read the Literature feature in your textbook.

Write About It

Response to Literature The poet creates a vivid impression of a leaf collecting light and water. Do print and online research to find out what happens as a plant grows new leaves. Then write an explanation of this sequence of events.

© Macmillan/McGraw-Hill

Name _____ Date _____ **Outline**

Vascular Plants

Use your textbook to help you fill in the blanks.

How are vascular plants classified?

1. Vascular plants have _____ that work together to transport water, food, and waste to all parts of the plant.
2. Scientists separate vascular plants into seedless plants and _____ .
3. Scientists then divide plants with seeds into plants that produce flowers and _____ .

How are seedless and seed plants different?

4. A seed contains an _____ and stored food used to develop and grow into a new plant.
5. This new plant shares the _____ of the two plants that produced the seed.
6. Some vascular plants do not _____ , or grow from them, they grow from spores.
7. A _____ is a single cell that can develop into new plant that is exactly like the plant that produced it.

Seed plants

8. Angiosperms are seed plants that _____ .
9. _____ , and almost all nuts come from angiosperms.
10. Gymnosperms are seed plants that _____ .
11. _____ produce seeds inside a cone.
12. Most gymnosperms are _____ , trees that lose only a few leaves at one time and constantly replace the leaves they have lost.

© Macmillan/McGraw-Hill

Name _____ Date _____

What do flowers do?

13. Flowers, the reproductive organ of angiosperms, usually have both _____ parts.

14. Pollen grains are transferred from a flower's _____ to the female part of the flower, the *pistil*, or to another flower's pistil.

15. This transfer is called _____ .

16. During fertilization, the pollen and egg cell join, and _____ .

17. As the seed develops, the ovary enlarges until it becomes a _____ , which protects the seeds inside it.

18. Many flowers smell sweet, while other flowers can imitate the smell of _____ to attract beetles and flies.

Summarize the Main Idea

19. What are two ways scientists divide vascular plants?

_____

_____

_____

_____

_____

_____

_____

_____

_____

© Macmillan/McGraw-Hill

Name _____ Date _____

Vocabulary

Vascular Plants

a. angiosperms	**d.** gymnosperms	**g.** spore
b. capsule	**e.** nonvascular	**h.** vascular
c. evergreens	**f.** seed	

Fill in the blanks.

1. _____ Seed plants that do not produce flowers.

2. _____ Seed plants that produce flowers.

3. _____ Filled with thousands of tiny spores.

4. _____ A single cell that can develop into a plant that is exactly like the plant that produced it.

5. _____ Contains an undeveloped plant and stored food.

6. _____ Plants that have specialized cells which work together to transport water, food, and waste.

7. _____ Plants such as mosses, hornworts, and liverworts also grow from spores.

8. _____ Trees that lose only a few leaves at one time and constantly replace the leaves they have lost.

© Macmillan/McGraw-Hill

Cloze Test

Name _____ Date _____

Vascular Plants

angiosperms	produce	spores
flowers	seedless	undeveloped
gymnosperms	specialized cells	vascular

Fill in the blanks.

Many different kinds of plants grace our planet, and we have to be able to identify special features in them. For example, plants that have _____ which work together to transport water, food, and waste to all parts of the plant, are called _____ plants. Scientists have separated vascular plants into two categories: _____ plants, and plants with seeds. Most common plants such as fruits, vegetables, and herbs, _____ seeds. Seeds contain an _____ plant and stored food. Some vascular plants, such as horsetails, club mosses, spike mosses, and ferns, do not produce seeds or grow from them. Instead, these plants grow from _____ . Some plants with seeds produce _____ and some do not. _____ are seed plants that produce flowers. Flowers are the reproductive organ of angiosperms. _____ are seed plants that do not produce flowers. These plants produce seeds inside a cone.

© Macmillan/McGraw-Hill

Name _____ Date _____ **Outline**

Plant Transport Systems

Use your textbook to help you fill in the blanks.

How do plants move materials?

1. _____ move up from the roots into the leaves.
2. Sugar is transported from the _____ to the roots or other parts of the plant.
3. A root is the part of a plant that absorbs water and minerals, stores food, and _____ .
4. A stem is the main stalk of a plant. The stem develops _____ and usually grows above the ground.
5. Inside the stem, materials _____ up and down through the transport system.
6. The leaf uses water and carbon dioxide to _____ , which the transport system moves throughout the plant so other plant cells can use it as food.

What is the transport system made of?

7. Under a microscope, you can see the _____ that form the transport system.
8. Xylem moves water and minerals _____ .
9. Phloem moves food from the plant's _____ to its other parts.
10. Many woody stems have a layer of cells called the cambium that separates the _____ from the _____ .
11. Bark is a tough outer covering that serves as a _____ for the tree.

© Macmillan/McGraw-Hill

Name _____ Date _____

12. Each year, a new layer of xylem forms an

_____ .

How are roots different?

13. Taproots have one large root with a _____ .

14. _____ are made up of thin, branching roots.

15. Prop roots grow like fingers out of the _____ .

16. Some plants have _____ , or roots that never touch the ground.

Summarize the Main Idea

17. Describe the transport system in vascular plants.

_____

_____

_____

_____

_____

_____

_____

_____

_____

_____

_____

_____

_____

_____

© Macmillan/McGraw-Hill

Name _____ Date _____

Vocabulary

Plant Transport Systems

a. cambium	**d.** roots	**g.** veins
b. leaf	**e.** stem	**h.** xylem
c. phloem	**f.** vascular plants	

Fill in the blanks.

1. _____ Plants that constantly move materials through the specialized cells in their transport system.

2. _____ Part of a plant that absorbs water and minerals, stores food, and holds the plant in place.

3. _____ The main stalk of a plant.

4. _____ Uses water and carbon dioxide to produce sugar.

5. _____ Transports minerals throughout the leaves.

6. _____ Moves water and minerals up from the roots.

7. _____ Moves food from the plant's leaves to its other parts.

8. _____ Where new xylem and phloem are produced.

© Macmillan/McGraw-Hill

Cloze Test

Name _____ Date _____

Plant Transport Systems

cambium	roots	transport system
leaf	sugar	vacuoles
microscope	tissue	water and minerals

Fill in the blanks.

How does a vascular plant eat and grow? Vascular plants are constantly moving materials through the specialized cells in their _____ . The _____ absorb water and minerals from the soil. Then, _____ travel up through the stem and into the leaves. When sunlight hits a _____ , it uses photosynthesis to make sugar from water and carbon dioxide. Then, the leaf sends _____ to the rest of the plant for nutrition. When you cut a thin slice of a plant stem or root, and look at it under a _____ , you can see the tissues that form the transport system. As water moves up the plant, some of it is stored in the _____ , or spaces, of the xylem tissue cells. The other transport system _____ is phloem. It moves food from the plant's leaves to its other parts. Many woody stems have a layer of cells that separate the xylem from the phloem, called the _____ .

© Macmillan/McGraw-Hill

Name _____ Date _____ **Outline**

Photosynthesis and Respiration

Use your textbook to help you fill in the blanks.

What do leaves do?

1. Leaves use energy from the Sun to make food from water and carbon dioxide in a process called _____ .
2. Photosynthesis is carried out in the _____ of the cells that are underneath the epidermis.
3. Chloroplasts contain chlorophyll, which is the chemical that absorbs and stores the _____ .
4. Tiny pores, called stomata, in the bottom of leaves take in _____ from the air.
5. When a plant has enough water, the _____ swell and pull open the stomata so the plant can breathe.

What is photosynthesis?

6. Photosynthesis means " _____ ."
7. Scientists express what happens during photosynthesis using this chemical equation: _____ .
8. During photosynthesis, plants produce _____ , a compound made from carbon, hydrogen, and oxygen.
9. Cellulose, the main substance that makes up the _____ in plants, is a carbohydrate.
10. When plants store sugar, they store it as starch, a molecule made up of _____ .
11. When you eat a vegetable, your body _____ from the carbohydrates stored in the plant.

© Macmillan/McGraw-Hill

Name _____ Date _____

Where does respiration happen?

12. When the plant needs energy to grow or repair itself, starches and sugars are broken down in a process called _____ .

13. The chemical equation for cellular respiration is: $C_6H_{12}O_6 + O_2 = 6CO_2 + 6H_2O$ + energy, which means sugar + oxygen = _____ .

14. Cellular respiration takes place in the _____ .

15. Photosynthesis produces food that stores energy, while _____ releases energy.

Summarize the Main Idea

16. How do plants make and use energy?

_____

_____

_____

_____

_____

_____

_____

_____

_____

_____

_____

_____

_____

© Macmillan/McGraw-Hill

Name _____ Date _____ **Vocabulary**

Photosynthesis and Respiration

a. CO_2 + energy (sun) + H_2O = sugar + O_2		**f.** chloroplasts
b. carbohydrate	**d.** cellulose	**g.** photosynthesis
c. cellular respiration	**e.** chlorophyll	**h.** stomata

Fill in the blanks.

1. _____ The process that uses energy from the Sun to make food from water and carbon dioxide.

2. _____ Photosynthesis is carried out in these, which are located in the cells that are underneath the epidermis.

3. _____ The chemical that absorbs and stores the energy of sunlight.

4. _____ Tiny pores in the bottom of leaves take in carbon dioxide from the air.

5. _____ A compound made from carbon, hydrogen, and oxygen.

6. _____ The main substance that makes up the cell wall in plants.

7. _____ Starches and sugars are broken down in the cells in this process.

8. _____ Scientists express what happens during photosynthesis using this chemical equation.

© Macmillan/McGraw-Hill

Cloze Test

Name _____ Date _____

Photosynthesis and Respiration

carbohydrate	chloroplasts	starch
cellular respiration	energy	stomata
chlorophyll	photosynthesis	water

Fill in the blanks.

How does the Sun give you the energy you need to do your school work? When a plant gets enough water, the guard cells in the leaf swell and pull open the _____ . The Sun shines on the plant so its leaves can make food from _____ and carbon dioxide. This process is called _____ , which means "putting together by light." Photosynthesis takes place in the _____ of the cells underneath the epidermis, or skin of the leaf. Chloroplasts contain _____ , a green chemical that absorbs and stores the energy of sunlight. Sugar is a _____ made from carbon, hydrogen, and oxygen. Plants store sugar as a _____ . When the plant needs energy to grow or repair itself, it breaks down starches and sugars in a process called _____ . When you eat a vegetable, or when you eat meat from an animal that eats plants, your body gets _____ from the sugars and carbohydrates stored in the plant.

© Macmillan/McGraw-Hill

Name _____ Date _____

Reading

A Year in the Life of a Forest

Did you know that forests breathe? Scientists can measure the gases in the forest air to gather data about the photosynthesis and respiration of the trees, animals, and other organisms that live there.

Take a look at the carbon dioxide data that scientists measured in the air from Howland Forest, a deciduous forest in Maine. Howland Forest has cold and snowy winters and hot and humid summers. How do these changes in seasons affect the amount of carbon dioxide in the air?

Spring

As the days become longer and warmer, activity in the forest grows. This increased activity results in higher levels of respiration, so the amount of carbon dioxide measured in the air starts to rise. The trees sprout new leaves and begin to photosynthesize.

Summer

Summer days are the longest and warmest of the year. Because the forest is so active, a lot of photosynthesis and respiration occurs. During the day, the amount of carbon dioxide is low. That's because the trees are transforming the carbon dioxide into food to store in their roots. During the night, the amount of carbon dioxide is high. That's because all of the life forms in the forest are still respiring, and the trees are not photosynthesizing. These two processes together result in the different day and night carbon dioxide levels you see in the graph.

Fall

Shorter days mean fewer hours of sunlight. Trees begin to lose their leaves and the forest becomes less active. The forest is photosynthesizing and respiring less. Day and night carbon dioxide levels become more similar.

Winter

Winter days are the shortest and coldest of the year. The forest is much less active. Most of the trees have lost their leaves, and there is no photosynthesis. Day and night carbon dioxide levels are very similar as all the life forms continue to respire.

© Macmillan/McGraw-Hill

Name _____ Date _____

Sequence of Events

- The sequence of events is the order in which events happen in time.
- Look for the event that happens first, then fill in what happens next and last.

Write About It

Sequence Create a sequence of events timeline based on the information in the article. Tell what happens first, next, and last as the seasons change in Howland Forest. Then use your timeline and the chart from the article to summarize the data collected from Howland Forest.

© Macmillan/McGraw-Hill

Name _____ Date _____ **Writing**

Saving Water the Yucca Plant Way

Read the Writing in Science feature in your textbook.

Write About It

Explanatory Writing Write an article for young gardeners. Explain the process of CAM photosynthesis. Research facts and details for your article.

Planning and Organizing

Help Ray create an outline for his article. Here are some topics he wants to cover. Place them in the outline form below.

- What happens during the day in CAM photosynthesis?
- What is the purpose of CAM photosynthesis?
- What is photosynthesis?
- What happens at night during CAM photosynthesis?
- How does the process of CAM photosynthesis work?

I. _____

II. _____

III. _____

A. _____

B. _____

IV. Why is the yucca plant special?

Now create an outline for your own article on a separate sheet of paper. Make it as detailed as possible. Add A, B, C points and subpoints (1, 2, 3) under these as necessary.

© Macmillan/McGraw-Hill

Name _____ Date _____

Now use a separate sheet of paper to write the first draft of your article.

Revising and Proofreading

Here is part of the report that Ray wrote. Help him combine his sentences. Use the transition word in parentheses. Make sure you punctuate the new sentence correctly.

1. In CAM photosynthesis, the stomates open at night. The air is cooler and the humidity is higher. (when)

   _____

   _____

2. It needs to avoid losing water. The yucca plant closes its stomates during the day. (because)

   _____

   _____

3. CAM photosynthesis is effective. It results in more efficient water use. (since)

   _____

   _____

Now revise and proofread your article. Ask yourself:

- Have I introduced my main idea about photosynthesis in yuccas?
- Have I included facts and details to show how this process works?
- Have I used examples and language appropriate for my audience?
- Have I used transition words and phrases to connect ideas?
- Have I ended with a strong conclusion about why yucca plants are special?
- Have I corrected all grammar errors?
- Have I corrected all problems in spelling, punctuation, and capitalization?

© Macmillan/McGraw-Hill

Name _____ Date _____

CHAPTER LEVEL
Vocabulary

Plant Structures and Functions

Choose the letter of the best answer.

1. What food do plants produce during photosynthesis?

a. carbohydrates
b. seeds
c. spores
d. starch

2. Seed plants that produce flowers are

a. angiosperms.
b. cambium.
c. gymnosperms.
d. phloem.

3. What tissue moves food from a plant's leaves to its other parts?

a. cambium **b.** phloem **c.** vein **d.** xylem

4. An undeveloped plant and stored food is contained in a(n)

a. angiosperm.
b. gymnosperm.
c. seed.
d. spore.

5. Energy stored during photosynthesis is released during a process called

a. carbohydrate.
b. cellular inspiration.
c. cellular perspiration.
d. cellular respiration.

6. New xylem and phloem are produced in the

a. cambium.
b. photosynthesis.
c. seed.
d. spore.

© Macmillan/McGraw-Hill

Name _____ Date _____

Choose the letter of the best answer.

7. When plants store sugar, they store it as

a. carbohydrates.

b. seeds.

c. spores.

d. starch.

8. Seed plants that do not produce flowers are

a. angiosperms.

b. gymnosperms.

c. phloem.

d. xylem.

9. Leaves use energy from the Sun to make food for a plant during the process of

a. cellular inspiration.

b. cellular respiration.

c. photogenesis.

d. photosynthesis.

10. A single cell that can develop into a new plant exactly like the old plant is a(n)

a. capsule.

b. seed.

c. spore.

d. unicell.

11. What tissue moves water up from a plant's roots?

a. cambium

b. phloem

c. vein

d. xylem

© Macmillan/McGraw-Hill

Name _____ Date _____

CHAPTER LEVEL
Concept Map

Human Body Systems

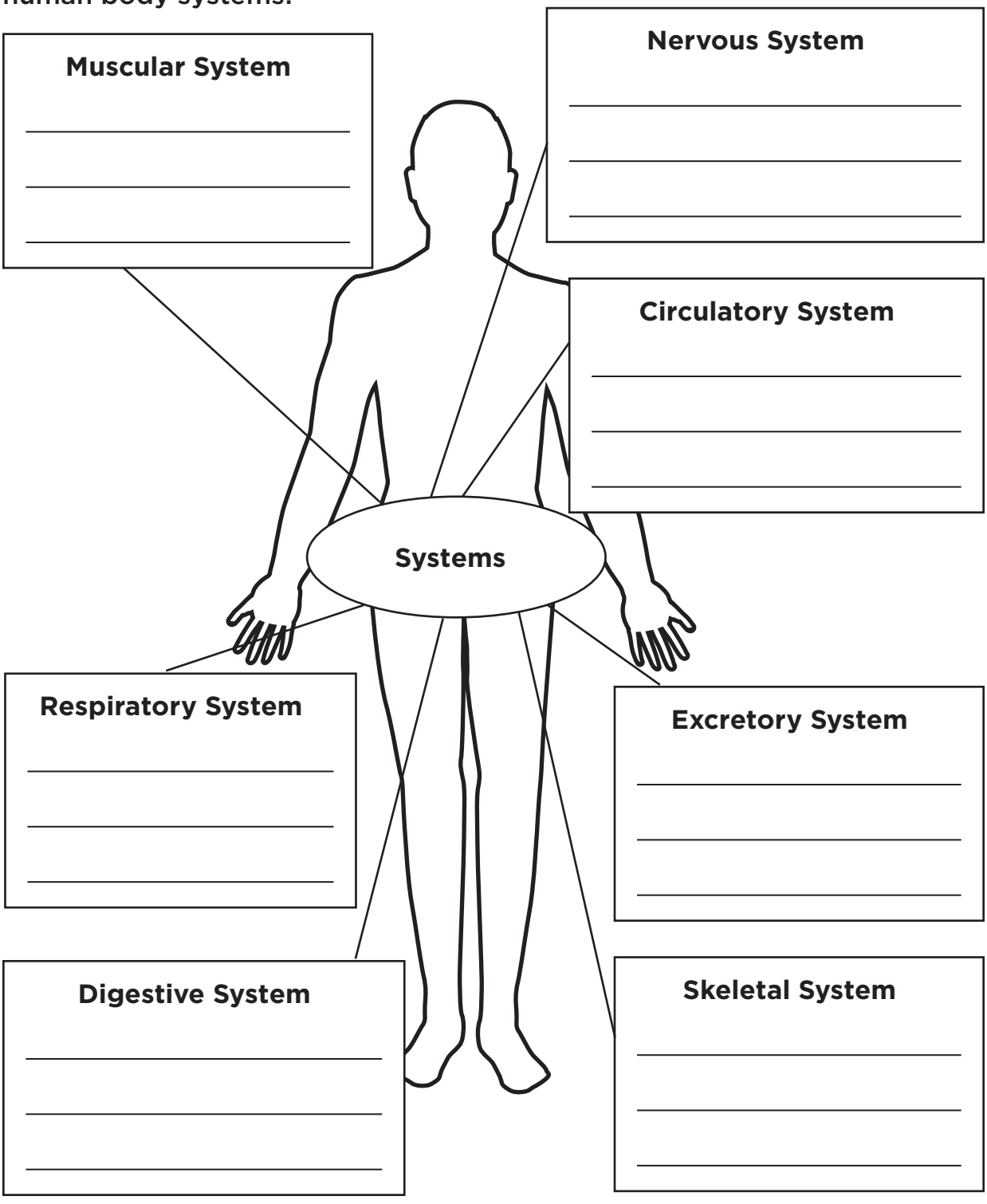

Complete the concept map with the information you learned about human body systems.

© Macmillan/McGraw-Hill

Name _____ Date _____

Bigger Muscles or a Stronger Heart?

Read the Literature feature in your textbook.

Write About It

Response to Literature In this article, you learned about the difference between aerobic and anaerobic exercise. Write a summary. Start by telling the main idea of the article. Then include important facts and details. Reach a conclusion at the end.

© Macmillan/McGraw-Hill

Name _____ Date _____ **Outline**

The Human Body

Use your textbook to help you fill in the blanks.

How is the human body organized to carry out life processes?

1. A group of similar cells that work together to carry out a function make up a(n) _____ .
2. Different tissues are organized into various _____ .
3. The organs then work together as part of a(n) _____ to perform specific activities or _____ .

Which organ systems are involved in protecting the body?

4. The _____ system includes skin and hair that cover your body and act as a barrier to protect it.
5. The _____ helps your body to heal and prevents it from getting sick.

Which organ systems are involved in controlling the body?

6. The _____ carries messages from one part of the body to another and controls your senses.
7. The _____ system controls the body's growth and responses.

Which organ systems are involved with supporting and moving the body?

8. The _____ system tightens and releases _____ to move body parts.
9. The _____ gives the body its shape, protects organs, and works with muscles to move the body.

© Macmillan/McGraw-Hill

Name _____ Date _____

Which organ systems are involved in moving necessary materials into, through, and out of the body?

10. The _____ carries oxygen into the lungs where it is transferred to the blood.

11. The _____ moves oxygen and nutrients to the cells, and takes carbon dioxide and waste from the cells.

12. The _____ system moves waste materials out of the body.

13. The _____ turns the food you eat into nutrients that are suitable for use by the body's cells.

Which of the body's organ systems are activated during these activities?

14. The _____ system is activated when you are suddenly frightened; it gives you the ability to run away fast.

15. The _____ is activated when you eat an apple; it breaks down the food for use by your cells.

16. The _____ is activated when you sweat; it carries waste from your body.

17. The _____ is activated when you respond to catch a ball; it sends messages to your muscles telling you to move your hands.

Summarize the Main Idea

18. How is the body organized to carry out life processes?

_____

_____

_____

_____

_____

© Macmillan/McGraw-Hill

Name _____ Date _____

Vocabulary

The Human Body

COABNR

ITCOYRURLAC

SIEDEVGIT

UENMIM

RAIH

Unscramble the words using the hints, then solve the puzzle.

1. The respiratory system brings in oxygen and takes out _____ dioxide.
2. The _____ system moves nutrients into cells and waste out of cells.
3. The _____ system turns food into nutrients for the cells.
4. A person with a strong _____ system does not catch many colds.
5. The body's integumentary system includes its skin and _____ .

It works like a well-oiled machine when all its systems work together. It's the

© Macmillan/McGraw-Hill

Cloze Test

Name _____ Date _____

The Human Body

cells	excretory system	organs
circulatory system	nervous system	organ system
digestive system	immune system	respiratory system
endocrine system	integumentary system	

Fill in the blanks.

The human body is well equipped to carry out all the necessary processes of life. The body has similar _____ , which work together and make up a tissue. Different tissues are organized into _____ . A complex activity, such as the breakdown of food for use by the cells, requires a(n) _____ . This specific function is performed by the _____ . Other organ systems are involved in the transport of materials into, through, and out of the body. These systems are the _____ , the _____ , and the _____ . Two organ systems that control the body's activities are the _____ and the _____ . Two other organ systems that protect the body are the _____ and the _____ . To do all the wonderful things that humans do, it is necessary that all the body's organ systems work together.

© Macmillan/McGraw-Hill

Name _____ Date _____ **Outline**

The Digestive System

Use your textbook to help you fill in the blanks.

Where do cells get energy to do work?

1. Your cells get energy from the _____ you eat.
2. _____ breaks down big food into simple substances so that tiny _____ can use it.
3. The body breaks down food both physically and _____ .
4. The body's _____ produce chemicals to help break down food.

Where does digestion begin?

5. When you bite into food, your teeth tear and grind the food into a small ball called a(n) _____ .
6. Your _____ , attached to the back of your mouth, has many _____ that allow you to taste sweet, salty, sour, and bitter things.
7. When the bolus is moved to the _____ or throat, it is finally swallowed into the _____ , the long muscular tube that connects to the stomach.

What are the special functions of various teeth in breaking down food?

8. The teeth used for biting food are found in the front of the mouth and are called _____ .
9. The _____ , the flat teeth in the back of your mouth, are used for crushing and grinding food.

© Macmillan/McGraw-Hill

Name _____ Date _____

What happens to food once it is swallowed and goes into the esophagus?

10. The esophagus is lined with _____ , which makes the inside slippery.

11. Muscles in the esophagus squeeze the food and move it along to the _____ .

12. After 4 to 6 hours in the stomach, the food is released into the _____ .

13. Finally the nutrients are absorbed inside the small intestine, which has hairy finger-like bumps called _____ .

What happens to the food that is not absorbed?

14. Food that could not be digested moves along to the _____ .

15. The _____ is the widest part of the large intestine.

Summarize the Main Idea

16. What are the basic steps of the digestion process?

_____

_____

_____

_____

_____

_____

_____

_____

© Macmillan/McGraw-Hill

Name _____ Date _____

Vocabulary

The Digestive System

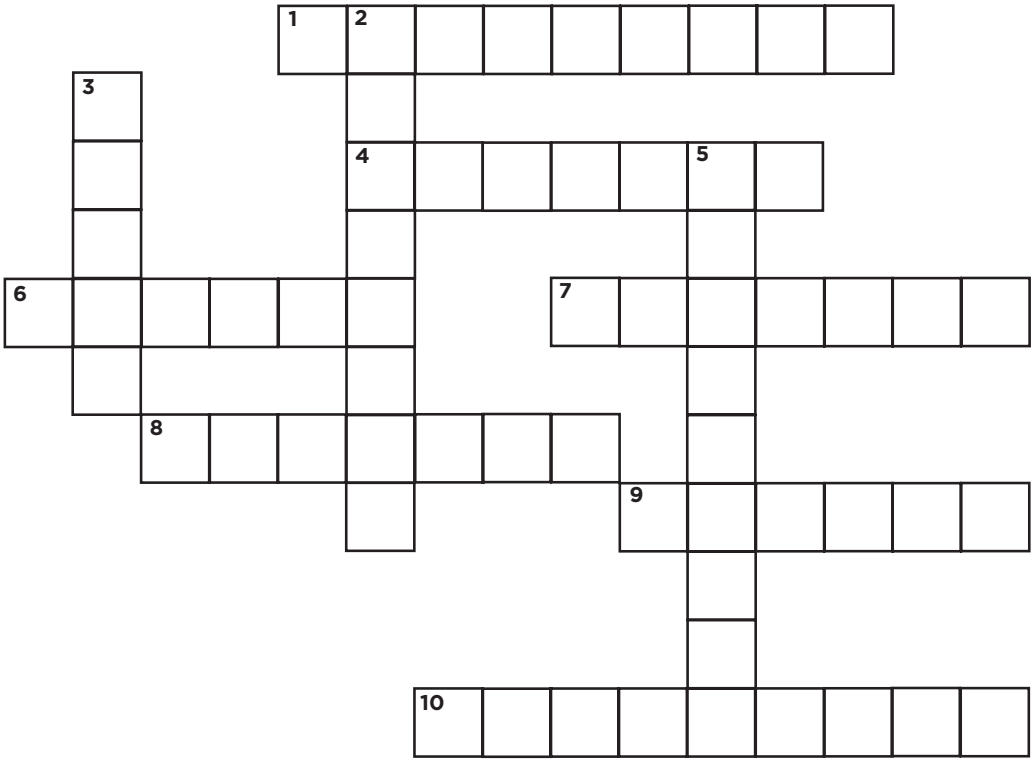

Use the following hints to fill in the crossword puzzle.

Across

1. the process that breaks down food into simple substances
4. pointy teeth used for cutting and tearing food
6. flat back teeth used for crushing and grinding food
7. has muscles that squeeze and mix food, as well as acids that break it down
8. another name for throat
9. found in the mouth, it starts softening food, breaking it down chemically
10. an organ that has villi to absorb the nutrients

Down

2. front teeth used for biting food
3. the widest part of the large intestine
5. a muscular tube that connects your mouth to your stomach

© Macmillan/McGraw-Hill

Cloze Test

Name _____ Date _____

The Digestive System

bile	colon	large intestine	small intestine
bolus	energy	molars	stomach
canines	esophagus	rectum	villi
chemically	incisors	saliva	

Fill in the blanks.

The function of the digestive system is to break food down so that the cells can use it. Food supplies _____ to the cells. Digestion begins in the mouth with the teeth where _____ bite the food, and _____ cut and tear it. _____ grind and crush the food into a small ball called _____ . _____ , a liquid found in the mouth, softens the bolus and starts breaking it down _____ . Swallowed food moves down the _____ to the _____ . In the stomach the liver adds _____ and the pancreas adds other digestive juices that break food down into a soupy liquid. Then the food moves to the _____ where it can be absorbed into the body through _____ . The leftover food that could not be digested moves to the _____ , which has the _____ as its widest part. The last part of the large intestine is the _____ .

© Macmillan/McGraw-Hill

Name _____ Date _____

Reading

Meet George Barrowclough

When most people think of predators, they picture long, sharp teeth that can rip into flesh. But did you know that some predators, like owls, have no teeth at all? An owl is a predator, an animal that hunts other animals, that eat and digest their food in an interesting way.

George Barrowclough is an ornithologist at the American Museum of Natural History. An ornithologist is a scientist who studies birds. He investigates a bird called the Northern spotted owl, found only in California, Oregon, Washington, and parts of Canada. Northern spotted owls are excellent hunters. They catch mostly rodents, including flying squirrels, woodrats, and mice.

Owl Pellets

When you eat, you chew first to break the food apart before swallowing it down to your stomach. Most of the time, when an owl eats a mouse, it swallows it whole. Then it relies on a part of its stomach called the gizzard to break the food down. The gizzard has digestive fluids that dissolve all of the soft tissue of the mouse.

The skeleton, teeth, fur, and claws don't have a lot of nutrients and are very hard for the owls to digest. So instead they are squeezed into a tight ball in the gizzard. Several hours later, the owl closes its eyes, coughs it up, and spits it out. This mass of mixed-up fur and bones is called a pellet.

Owl pellets may look gross to some people, but scientists like George find them fascinating. That's because scientists get a lot of information from owl pellets. They can find out what kinds of animals the owls prey on and how they hunt. This information is especially important because the Northern Spotted Owl is an endangered species of bird. The more we learn about these owls and what they need to survive, the better we are able to protect them.

© Macmillan/McGraw-Hill

Name _____ Date _____

Main Idea and Details

- Look for the central point of a selection to find the main idea.
- Details are important parts of the selection that support the main idea.

Write About It

Main Idea Think about the article you just read. Look for the main topic or central idea of the article. Write the main idea of the article and give one detail from the article that supports the main idea.

© Macmillan/McGraw-Hill

Name _____ Date _____ **Outline**

The Respiratory System

Use your textbook to help you fill in the blanks.

What does your respiratory system do?

1. Your cells use _____ to break down nutrients and get energy.
2. Nutrients enter the blood through your digestive system, but oxygen enters through your _____ system.
3. When you breathe out, _____ , a gas waste product, is pushed out of the body.

How does the respiratory system exchange carbon dioxide and oxygen in the blood?

4. In your lungs, air is drawn down through a series of tubes surrounded by _____ , or tiny blood vessels.
5. Oxygen enters the capillaries and _____ from the capillaries passes into the lungs.
6. When you _____ , the lungs empty of air, which contains the carbon dioxide.
7. The _____ , a large flat sheet of muscle, controls movement of air in and out of the lungs.

What are the main steps in respiration?

8. Air flows in through your nose and enters your mouth. It passes through your _____ , or throat, and over your _____ , or voice box.
9. A flap of tissue that closes when you swallow to prevent food from entering the airway is called the _____ .

© Macmillan/McGraw-Hill

Name _____ Date _____

10. After passing the larynx, air enters the _____ , or windpipe, a strong tube that divides into two branches.

11. In the lungs, the branches of the trachea continue to divide into smaller and smaller branches called _____ .

12. At the end of the smallest bronchi are tiny, thin sacs called _____ , where the gas exchange takes place.

13. The walls of the alveoli are so thin that gases like oxygen and carbon dioxide can pass through them by a process called _____ .

What is cell respiration?

14. Oxygen in the bloodstream flows into the cell's _____ .

15. In the mitochondria, glucose and oxygen react to produce carbon dioxide, water and _____ .

16. Energy is stored within a cell in a substance called _____ .

17. _____ is the breaking down of glucose to release energy for the cell.

Summarize the Main Idea

18. What does the respiratory system do?

_____

_____

_____

_____

_____

© Macmillan/McGraw-Hill

Name _____ Date _____

Vocabulary

The Respiratory System

GIPDAAHRM [ ][ ][ ][ ][ ][ ][ ][ ][ ]
1 6

TITGIPSEOL [ ][ ][ ][ ][ ][ ][ ][ ][ ][ ]
2 4 5

IFNIOSUDF [ ][ ][ ][ ][ ][ ][ ][ ][ ]
3

KABRE [ ][ ][ ][ ][ ]
8

ESLUCGO [ ][ ][ ][ ][ ][ ][ ]
7 9

Unscramble the words using the hints, then solve the puzzle.

1. The large flat muscle that controls your breathing is called the _____ .

2. The flap of tissue that closes when you swallow to protect you from choking is the _____ .

3. The passage of oxygen or carbon dioxide through a cell membrane is a process called _____ .

4. Cellular respiration occurs when cells _____ down nutrients to get energy.

5. _____ and oxygen react inside a cell's mitochondria to produce carbon dioxide, water, and energy.

The best advice for keeping a healthy respiratory system is:

[ ][ ][ ][ ] [ ][ ][ ][ ][ ] !
1 2 3 4 5 6 7 8 9

© Macmillan/McGraw-Hill

Cloze Test

Name _____ Date _____

The Respiratory System

alveoli	diaphragm	glucose	mitochondria
bronchi	diffusion	inhale	respiratory system
carbon dioxide	exhale	lungs	trachea

Fill in the blanks.

Your cells need oxygen to break down food for energy. Oxygen enters the body through your _____ . When you _____ , air passes through your nose and mouth and enters your _____ , or windpipe. The trachea lets air into your right and left _____ . The lungs expand as air flows into smaller branched tubes called _____ . At the end of the bronchi are tiny sacs called _____ . Here oxygen flows through the alveoli's walls into the blood cells in a process called _____ . The blood carries a waste product called _____ from the blood to the tubes of the lungs. Carbon dioxide is pushed out of the body when the lungs _____ . The muscle that controls the movement of gases through the lungs is called the _____ . Oxygen in the blood can flow into a cell's _____ , where it reacts with a type of sugar called _____ . This reaction releases energy to the cell.

© Macmillan/McGraw-Hill

Name _____ Date _____ **Outline**

The Circulatory System

Use your textbook to help you fill in the blanks.

What does your circulatory system do?

1. The circulatory system is a transport system that brings materials to and from your body's organs, tissues, and _____ .
2. The circulatory system is made up of the _____ , _____ , and _____ .
3. Blood from the heart is pumped into _____ , which carry the blood mixed with oxygen from the heart to the body.
4. Oxygen and nutrients pass from the blood to the body's tissues through the thin walls of the _____ .
5. The _____ take the blood that carries carbon dioxide back from the body to the heart.

How does carbon dioxide leave the blood and how does oxygen enter?

6. The blood is pumped to the _____ , where carbon dioxide is exhaled, and oxygen is inhaled.

What are the parts of the heart and what are their functions?

7. The heart, a fist-sized muscle, is located behind a bone called the _____ in the center of your chest.
8. _____ , a protective sac of tissue, surrounds the heart.
9. Each side has two chambers; the upper chamber, or _____ , and the lower chamber, or _____ .

© Macmillan/McGraw-Hill

Name _____ Date _____

10. Blood coming from the body is _____ – poor and _____ – rich.

11. The heart pumps the blood to the lungs through the _____ .

12. Blood comes back from the lungs to the left side of the heart through the _____ .

13. Blood leaves the heart through the _____ , an artery, and is pumped to the body.

14. The heart has _____ that automatically close to stop blood from flowing in the wrong direction.

What are the parts of the blood and what are their functions?

15. _____ carry oxygen and carbon dioxide to and from the lungs and the rest of the body.

16. _____ are large blood cells that fight germs entering the body; they also break down dead cells.

17. _____ are cell fragments that prevent blood from leaking through capillaries.

Summarize the Main Idea

18. What does the circulatory system do?

_____

_____

_____

_____

_____

_____

_____

© Macmillan/McGraw-Hill

Name _____ Date _____

Vocabulary

The Circulatory System

MIRTUA

NILRECTEV

NOXYGE

TASLELPTE

RAIESRET

LILPIASACRE

Unscramble the words using the hints, then solve the puzzle.

1. The upper chamber of the heart is called the

_____ .

2. The lower chamber of the heart is called the

_____ .

3. Blood is _____ – poor coming into the right side of the heart from the body.

4. _____ are part of the blood formed of small cell fragments. They form clots to stop bleeding.

5. _____ are thick-walled blood vessels that carry blood away from the heart.

6. _____ are tiny blood vessels that have walls thin enough for carbon dioxide and oxygen to be exchanged.

A strong cardiovascular system is developed through regular _____ .

© Macmillan/McGraw-Hill

Cloze Test

Name _____ Date _____

The Circulatory System

arteries	capillaries	platelets	white
atrium	carbon dioxide	red	
blood	heart	veins	
blood vessels	oxygen	ventricle	

Fill in the blanks.

The circulatory system carries needed supplies like food and oxygen to various organs and tissues, and it takes away wastes. The circulatory system consists of the _____ , _____ and _____ . The heart itself is divided into four chambers the upper left and right _____ and lower left and right _____ . There are three types of blood vessels: the _____ that carry blood to the heart from the body, the _____ that carry blood from the heart to the body and the _____ that connect the two. An important station in the blood's trip through the body is the lung where _____ blood cells get _____ and leave _____ . The blood's _____ cells fight germs and break down dead cells. _____ keep blood from leaking through the thin walls of the capillaries. They also form scabs that stop cuts from bleeding.

© Macmillan/McGraw-Hill

Name _____ Date _____

Reading

Meet Adriana Aquino

Water covers about two-thirds of the Earth's surface, and fish live in almost every corner of it. In tropical seas where coral reefs are found, the water is warm. In oceans near the poles, the water is below freezing. How do fish survive in these different conditions?

Adriana Aquino is a scientist at the American Museum of Natural History. She's studied several fish species from around the world. The fish she studies are from many different environments. Adriana specializes in their body structure and form. Some of the fish she is interested in have developed amazing adaptations to their circulatory systems that allow them to live in these different environments.

One of these adaptations allows fish to live in some of the coldest places on Earth, like the icy cold waters of the Arctic and Antarctic oceans. You might think that the fish swimming in water below 0˚C would freeze solid, but they do not. What stops them from freezing?

These fish have a special protein in their blood. This "antifreeze" protein in the circulatory systems of these fish stops the blood from freezing. Even a single ice crystal can be deadly to a fish. Once one crystal grows, others can cluster around it, eventually freezing the blood. If the blood freezes, the circulatory system fails. The frozen blood stops circulating and no longer carries oxygen and nutrients to cells. The antifreeze proteins stop this from happening by surrounding any ice crystals and binding to their sides. This stops the crystals from clustering. And that's how these fish can survive in the coldest waters of the world.

© Macmillan/McGraw-Hill

Name _____ Date _____

Main Idea and Details

- Look for the central point of a selection to find the main idea.
- Details are important parts of the selection that support the main idea.

Write About It

Main Idea Tell how the fish that live in the Arctic and Antarctic oceans are able to keep from freezing. Explain what would happen if a fish did not have this adaptation to the cold water. Research and explain other adaptations fish in cold environments use to survive.

© Macmillan/McGraw-Hill

Name _____ Date _____ **Outline**

The Excretory System

Use your textbook to help you fill in the blanks.

What does the excretory system do?

1. The excretory system removes _____ from your body.

2. Solid waste leaves the body through the _____ system. Carbon dioxide leaves the body through the _____ system. Urine leaves through the _____ system, and sweat leaves through the _____ system.

3. The urinary system includes the _____ , the _____ , and the _____ .

What organs filter your blood?

4. Before blood moves into the _____ , it must pass through the liver, which helps the body break down food by producing _____ .

5. The liver removes unnecessary or even _____ substances from the blood and converts the food parts it cannot break down into _____ .

6. When blood leaves the liver, it contains wastes that need to be _____ or separated out.

7. The kidneys are _____ organs that _____ substances from the blood that the body does not need, and they also _____ substances to the blood that the body does need.

© Macmillan/McGraw-Hill

Name _____ Date _____

How does the kidney filter blood?

8. _____ are individual, tiny filters in the kidneys that separate waste from the useful materials in the blood.

9. Each nephron has a _____ tube that has a _____ membrane.

10. As this membrane allows some things to pass but stops others, it gathers all of the unusable waste in a collecting _____ .

11. The collected wastes are _____ and other unusable products, which the kidneys later turn into _____ .

12. The _____ is the tube that carries urine from the bladder to the outside of the body.

What does sweat do?

13. Sweat helps the body get rid of wastes and _____ by pushing sweat collected in sweat glands up into the pores and then onto the surface of the skin.

Summarize the Main Idea

14. Briefly explain the basic jobs of the kidneys, the nephrons, the bladder, and the urethra.

_____

_____

_____

_____

_____

_____

_____

© Macmillan/McGraw-Hill

Name _____ Date _____

Vocabulary

The Excretory System

K	B	Q	C	J	B	U	D	Y	K
I	S	L	Z	A	R	M	R	B	I
L	N	G	A	E	E	O	X	Q	D
Z	Z	Q	T	D	T	R	C	U	N
B	F	H	Y	E	D	O	U	C	E
J	R	G	R	V	D	E	Z	G	Y
A	P	C	R	D	S	N	R	H	S
I	X	N	E	P	H	R	O	N	S
E	Y	R	A	N	I	R	U	J	D
A	R	W	H	V	R	V	Z	H	A

Use the clues below to help you find the words hidden in the puzzle.

1. An organ that temporarily stores urine and stretches from the size of a plum to the size of a grapefruit depending on how full it is. _____

2. The system that removes waste products from the body. _____

3. Bean-shaped organs that filter wastes out of the blood, send useful particles back to the blood, and produce urine. _____

4. Individual, tiny filters that separate wastes from useful materials in the blood, and number more than 1 million in each kidney. _____

5. What the parts of food that the liver cannot break down are converted into. _____

6. The tube that carries urine from the bladder to the outside of the body. _____

7. The system that includes the kidneys, bladder, and urinary tract. _____

© Macmillan/McGraw-Hill

Cloze Test

Name _____ Date _____

The Excretory System

artery	kidneys	returned	ureters
bile	nephrons	sweat	useful
ducts	pores	tubes	

Fill in the blanks.

The job of the excretory system is to get rid of wastes. In the integumentary system, sweat glands push _____ that contains wastes to the surface of the skin through _____ . In the urinary system, waste products are filtered, and useful products are _____ to the blood. The process of the urinary system starts when the liver produces _____ to break down food. Whatever broken-down food the body cannot use leaves the liver as urea. Next, the blood containing urea flows into the bean-shaped _____ through a(n) _____ and then to capillaries. Once the blood reaches the _____ , or individual, tiny filters, it will be separated so that _____ materials are sent back to the blood. Wastes will get caught up in _____ with semipermeable membranes and then will be held in collecting _____ . The urea and other wastes reach the bladder through tubes called _____ . A signal goes to the brain to indicate that the bladder needs to be emptied.

© Macmillan/McGraw-Hill

Name _____ Date _____

Writing

Dr. Kolff Great Inventor

Read the Writing in Science feature in your textbook.

Write About It

Persuasive Writing Suppose your school wants to give someone an award. Write a letter that persuades your principal to give the award to Dr. Kolff. Use convincing facts and details to back up your arguments.

Planning and Organizing

Gloria plans to include her opinions or arguments about Dr. Kolff, and then back them up with facts. Here are five sentences that she wrote. Write O by each sentence that gives her opinion. Write F by each statement that gives a fact.

1. _____ Dr. Kolff is a dedicated humanitarian whose life demonstrates his concern for human welfare.
2. _____ In the midst of the horrors of World War II, Dr. Kolff started the first blood bank on the continent of Europe.
3. _____ After the war, he sent free dialysis machines to England, Canada, and the United States.
4. _____ Dr. Kolff's two life-saving machines are among the most important inventions ever.
5. _____ Working with Dr. Robert Jarvik and Dr. Don Olsen, he developed the mechanical heart.

Now write an opinion you could use in your editorial. Then, write two facts that back it up.

1. Opinion: _____
2. Fact: _____
3. Fact: _____

© Macmillan/McGraw-Hill

Name _____ Date _____

Now write the first draft of your editorial on a separate sheet of paper. Begin by clearly stating your position. Present the facts and evidence in a logical order. End with your strongest reason.

Revising and Proofreading

Read this passage from Gloria's report. There are eleven errors. Proofread this passage and correct the errors.

When willem kolff was a young boy growing up in the netherlands he decided he didnt want to be a doctor because doctors have to see people dye every day. However, he did become a doctor, studing at the university of leiden. As a result of his invention of the artificial kidney machine and the artificial heart many people now live longer lifes.

Now revise and proofread your editorial. Ask yourself:

- Have I clearly stated why Dr. Kolff should receive a lifetime achievement award?
- Have I supported my arguments or opinions with convincing facts and reasons?
- Have I included evidence from research on the subject?
- Have I presented evidence in logical order?
- Have I shown that I understand the purpose and format of an editorial?
- Have I corrected all grammar errors?
- Have I corrected all errors in spelling, punctuation, and capitalization?

© Macmillan/McGraw-Hill

Name _____ Date _____

CHAPTER LEVEL
Vocabulary

Human Body Systems

Choose the letter of the best answer.

1. Your skin and hair are parts of your

a. endocrine system.
b. excretory system.
c. immune system.
d. integumentary system.

2. What organ(s) filter waste from the blood?

a. bladder
b. kidneys
c. small intestine
d. urethra

3. The body system you use for movement is the

a. muscular system.
b. nervous system.
c. respiratory system.
d. urinary system.

4. The system that removes waste from your body is the

a. digestive system.
b. endocrine system.
c. excretory system.
d. integumentary system.

5. The system that controls your body's growth and responses is the

a. endocrine system.
b. excretory system.
c. immune system.
d. integumentary system.

6. The body system that helps you heal is the

a. circulatory system.
b. immune system.
c. integumentary system.
d. respiratory system.

7. Blood cells carrying carbon dioxide return to the heart through

a. arteries. **b.** capillaries. **c.** veins. **d.** lungs.

© Macmillan/McGraw-Hill

Name _____ Date _____

Choose the letter of the best answer.

8. What is another name for the throat?

a. esophagus **b.** larynx **c.** pharynx **d.** trachea

9. What body system includes the kidneys and bladder?

a. circulatory system
b. digestive system
c. reproductive system
d. urinary system

10. Oxygen and carbon dioxide move in and out of blood through the walls of the

a. arteries. **b.** capillaries. **c.** veins. **d.** vessels.

11. Food is broken down to supply energy for your body in the

a. digestive system.
b. endocrine system.
c. excretory system.
d. reproductive system.

12. Flat teeth in the back of your mouth that crush and grind food are

a. canines. **b.** fangs. **c.** incisors. **d.** molars.

13. The muscular organ that pumps blood throughout your body is your

a. diaphragm. **b.** heart. **c.** larynx. **d.** pharynx.

14. Digested food is absorbed in the

a. colon.
b. large intestine.
c. small intestine.
d. stomach.

15. What system brings in oxygen for your cells to use?

a. reproductive system
b. digestive system
c. endocrine system
d. respiratory system

© Macmillan/McGraw-Hill

Name _____ Date _____

CHAPTER LEVEL
Concept Map

Earth's Water

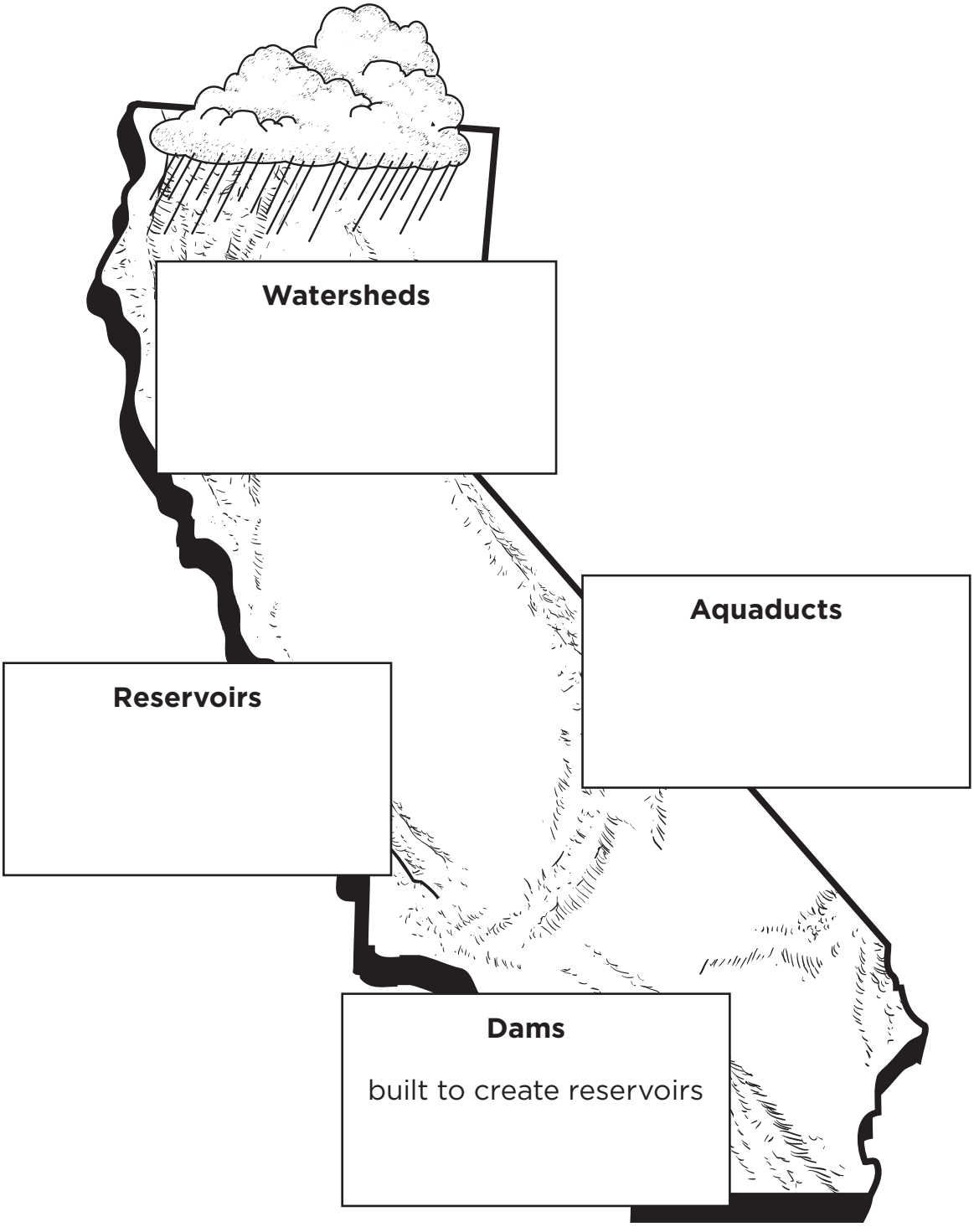

Complete the concept map with the information you learned about Earth's water.

© Macmillan/McGraw-Hill

Name _____ Date _____

Mono Lake

Read the Literature feature in your textbook.

Write About It

Response to Literature The Mono Basin Aqueduct was built to help solve the water crisis in Los Angeles in 1939. Write a personal narrative. Tell about an experience that showed you how important water is to our everyday lives.

© Macmillan/McGraw-Hill

Name _____ Date _____ **Outline**

Earth: The Blue Planet

Use your textbook to help you fill in the blanks.

How much of Earth's surface is covered by water?

1. A large body of salt water is called a(n) _____ .
2. About _____ of the surface of Earth is covered by oceans.
3. People use different natural _____ from the ocean for food, energy, and recreation.

What makes the ocean salty?

4. As _____ runs downhill, it picks up salt from dirt and rocks.
5. Rivers carry this _____ into the ocean.
6. _____ provides heat that evaporates fresh water from the ocean.
7. _____ pound on rocks and sand, and undersea _____ erupt, adding salt to the ocean.
8. The concentration of salt in the ocean is about _____ , which causes ocean water to taste salty.

© Macmillan/McGraw-Hill

Name _____ Date _____

Where is Earth's fresh water found on Earth's surface?

9. Frozen ice sheets contain most of the _____ on Earth.

10. Greenland and _____ have the only ice sheets in the world.

11. Some fresh water is frozen in _____ , which are large bodies of ice that move slowly over land.

12. Fresh water flows across Earth's surface in

_____ .

13. Most _____ are small to medium-sized bodies of water that are surrounded by land and hold fresh water.

Summarize the Main Idea

14. Describe the two kinds of water that cover three-fourths of Earth's surface.

_____

_____

_____

_____

_____

_____

_____

_____

_____

_____

_____

_____

© Macmillan/McGraw-Hill

Name _____ Date _____

Vocabulary

Earth: The Blue Planet

a. ocean	**c.** evaporation	**e.** ice sheet
b. fresh water	**d.** water vapor	**f.** glacier

Match the correct letter with the description.

1. _____ Tiny droplets of water.

2. _____ A large body of salt water.

3. _____ A slowly moving ice sheet.

4. _____ The process of a liquid turning into a gas.

5. _____ A huge slab of ice and snow covering a large area of land.

6. _____ Water that contains little or no dissolved salts.

© Macmillan/McGraw-Hill

Cloze Test

Name _____ Date _____

Earth: The Blue Planet

concentration	fresh water	ocean	volcanoes
evaporates	natural resources	salt	

Fill in the blanks.

Oceans cover most of Earth's surface. A(n) _____ is a large body of salty water. People use different _____ from the ocean for food, energy, and recreation. _____ contains little or no dissolved salts and covers only a small fraction of Earth's surface. Rain dissolves _____ from soil and rocks, then streams and rivers carry it to the ocean. Heat from sunlight _____ ocean water, leaving salt behind. Undersea _____ erupt and also add salt to the ocean. Over millions of years, the _____ of salt in the ocean has increased to about 3.5 percent. Water with this amount of salt is called salt water.

© Macmillan/McGraw-Hill

Name _____ Date _____ **Outline**

The Water Cycle

Use your textbook to help you fill in the blanks.

What makes water change form?

1. The three forms of water are _____ , _____ , and _____ .
2. When heat is taken away from liquid water, it changes into a(n) _____ .
3. Evaporation happens when liquid water turns into a(n) _____ .

What happens to water after it evaporates?

4. Moving air is called a(n) _____ or _____ .
5. Cold air is more _____ than warm air.

How do clouds form?

6. _____ form high in the sky, usually from ice crystals.

© Macmillan/McGraw-Hill

Name _____ Date _____

Will it rain?

7. Drops of liquid water in _____ are pulled down by their weight.

8. If the temperature is _____ freezing, drops of water become solid, forming sleet, hail, or snow.

9. Snowflakes are formed when water vapor turns directly into solid _____ .

How is water recycled?

10. The _____ is the continuous movement of water between Earth's surface and the air.

Summarize the Main Idea

11. Describe the three steps that cause water to change during the water cycle.

_____

_____

_____

_____

_____

_____

_____

_____

_____

_____

_____

_____

© Macmillan/McGraw-Hill

Name _____ Date _____

Vocabulary

The Water Cycle

a. sea breeze	**c.** land breeze	**e.** precipitation
b. condensation	**d.** fog	**f.** water cycle

Match the correct letter with the description.

1. _____ The continuous movement of water between Earth's surface and the air.

2. _____ The movement of air from the water to the land.

3. _____ The movement of air from the land to the water.

4. _____ Water that falls from the air to the ground as rain, sleet, hail, or snow.

5. _____ When water changes from vapor to liquid form.

6. _____ A cloud that forms near the ground.

© Macmillan/McGraw-Hill

Cloze Test

Name _____ Date _____

The Water Cycle

condensation	evaporation	precipitation	rises
droplets	hail	rain	temperature

Fill in the blanks.

Water on Earth is never lost. Water changes from a liquid to a gas during _____ . Then the water vapor _____ in the air. As water vapor moves higher, it turns into tiny water _____ . This change from gas to liquid is called _____ . When water droplets get heavy enough, they fall to the ground in the form of _____ . This can be in liquid form as _____ , or frozen as snow or _____ . The type of precipitation depends on the _____ . When water returns to Earth's surface, the water cycle begins again.

© Macmillan/McGraw-Hill

Name _____ Date _____ **Outline**

Freshwater Resources

Use your textbook to help you fill in the blanks.

Where is Earth's usable fresh water found?

1. Much of Earth's usable freshwater resources are obtained from _____ , _____ , and _____ .
2. People build _____ across rivers to form reservoirs.
3. Layers of rock and soil that allow water to flow through are called _____ .
4. Some of the fresh water used by people comes from _____ , or man-made lakes.
5. If people live far away from streams, rivers, and lakes, they can get their water from _____ .

What is a watershed?

6. A(n) _____ is the name for an area of land from which water _____ into a specific river.
7. As _____ flows through a watershed, it replaces water that rivers, lakes, and oceans lose through evaporation.
8. _____ help control the flow of water through a watershed.
9. A(n) _____ occurs when water pours over the banks of a body of water.

© Macmillan/McGraw-Hill

Name _____ Date _____

What causes polluted water?

10. _____ or polluted water contains substances that can be harmful.

11. Governments have passed _____ to control water pollution.

How are freshwater resources cleaned?

12. _____ is added to water to kill harmful bacteria.

Summarize the Main Idea

13. Why is usable fresh water considered a limited resource?

_____

_____

_____

_____

_____

_____

_____

_____

_____

_____

_____

_____

_____

_____

_____

_____

© Macmillan/McGraw-Hill

Name _____ Date _____

Vocabulary

Freshwater Resources

a. aquifer	**d.** flood	**g.** watershed
b. contaminate	**e.** pollute	**h.** groundwater
c. dam	**f.** reservoir	

Fill in the blanks.

1. _____ When water runs over the banks of a body of water.
2. _____ An area of land where water drains into a specific body of water.
3. _____ To dirty, or pollute, a material such as fresh water.
4. _____ A barrier built across a stream or a river.
5. _____ A man-made lake that is used to store water.
6. _____ Underground layers of rock and soil that absorb water.
7. _____ To dirty, or contaminate, a material such as fresh water.
8. _____ Source of water reached by drilling or digging wells.

© Macmillan/McGraw-Hill

Cloze Test

Name _____ Date _____

Freshwater Resources

aquifers	dams	precipitation
chlorine	flood	reservoirs
contaminated	pollution	watersheds

Fill in the blanks.

Fresh water is a precious resource. People build _____ across rivers to create _____ of fresh water. Forms of _____ such a rain and snow fall onto areas of land that drain into rivers. These areas are called _____ . Water also flows through underground _____ . If too much rain comes too fast, water overflows, causing a(n) _____ .

Fresh water can become _____ . This makes the water unsafe to use. Water treatment facilities use _____ to kill bacteria in drinking water, making it safe. Governments also pass laws to prevent water _____ . These actions help keep fresh water safe for everyone.

© Macmillan/McGraw-Hill

Name _____ Date _____

Writing

Water Resources in California

Read the Writing in Science feature in your textbook.

Write About It

Persuasive Write a letter to the mayor of your town. Explain a need that the students in your community have and why people should help. State your position clearly and support it with relevant facts and evidence organized in a logical way.

Planning and Organizing

Write three sentences you could use in your letter. The sentences should explain the students' need and persuade people to help.

1. _____

_____

2. _____

_____

3. _____

_____

© Macmillan/McGraw-Hill

Name _____ Date _____

Drafting

Now use the guidelines below to write your persuasive letter. Use the business-letter format.

1. Write your complete address and the date.
2. Write the name of the person to whom you are writing, the organization, and the address.
3. Write the salutation, or greeting. Put a colon at the end of it.
4. Write the body of the letter. First explain why you are writing and state your position. Then provide facts and evidence that back up your opinion. Finally tell what you want to happen.
5. Write the closing. Use words such as "Sincerely" or "Yours truly." Put a comma after these words and sign your name.

(1) _____ _____

_____

(2) _____

_____

_____

(3) _____

(4) _____

_____

_____

_____

_____

_____

_____

(5) _____

© Macmillan/McGraw-Hill

Name _____ Date _____ **Outline**

California's Water Supply

Use your textbook to help you fill in the blanks.

Where does California's fresh water come from?

1. Most of California's people live in the _____ part of the state.
2. However, most of California's _____ falls in the northern part of the state.
3. A(n) _____ is a long period of dry weather.
4. Some of the fresh water Californians use comes from water _____ , or recycled water.
5. _____ supply about 30 percent of California's fresh water.

How is fresh water supplied to Californians?

6. For more than a hundred years, local, state, and federal governments have built different ways to _____ and store fresh water in California.
7. People build water channels called _____ to move water from place to place.
8. Los Angeles gets water from _____ and _____ .
9. Californians have to make _____ about the best uses of their water.

© Macmillan/McGraw-Hill

Name _____ Date _____

How can California save water?

10. Since their water supply is limited, Californians have focused on water _____ .

11. Think of water conservation as a way to keep from _____ water.

12. Watering lawns uses _____ of a household's water.

Summarize the Main Idea

13. Where does California's water supply come from?

_____

_____

_____

_____

_____

_____

_____

_____

_____

_____

_____

_____

_____

_____

_____

_____

© Macmillan/McGraw-Hill

Name _____ Date _____

Vocabulary

California's Water Supply

a. aqueduct	**c.** drought
b. conservation	**d.** reclamation

Match the correct letter with the description.

1. _____ A channel where water travels from place to place.

2. _____ A long period of dry weather.

3. _____ Preventing the wasting of water.

4. _____ Recycling used water.

© Macmillan/McGraw-Hill

Cloze Test

Name _____ Date _____

California's Water Supply

reclamation	recycle	southern
aqueducts	drought	
northern	reservoirs	

Fill in the blanks.

Californians get most of their fresh water from running water., standing water, and underground water. Most of California's rain falls in the _____ part of the state, while most people live in the _____ part of the state. Dams on rivers form _____ of water for people to use. Then water is transported through _____ to where people live.

However, the water supply may not be enough, especially during a(n) _____. Californians also use water from _____ projects. These projects _____ water so it can be used again. Californians have learned to conserve water because they cannot afford to waste it.

© Macmillan/McGraw-Hill

Name _____ Date _____

Reading

Getting the Salt Out

Why does California have water shortages when it is right next to the Pacific Ocean? People cannot drink ocean water because of the salts that are dissolved in it.

The island of Santa Catalina lies off the coast of Southern California. It is completely surrounded by the Pacific Ocean. However, people on the island use water from the ocean all the time — to water crops, to take showers, and even to drink. How can they drink and use the salty ocean water? The water is transformed from salty to fresh at the Santa Catalina desalination plant. Desalination means to take the salt out.

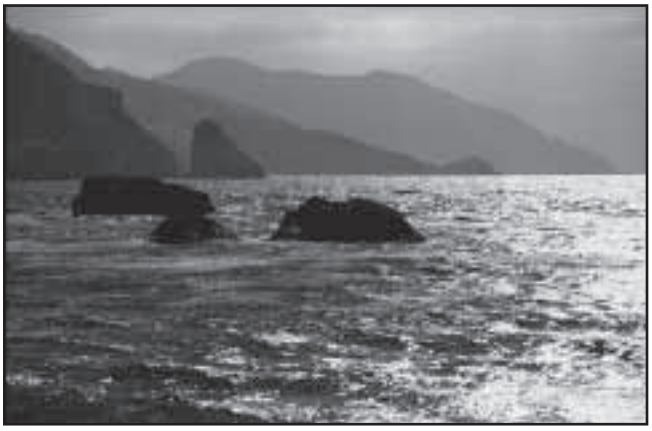

At the desalination plant, ocean water is taken from an ocean water well. Once it is moved into the plant, salt and other impurities are removed from the water. The fresh water that is produced can now be used by people.

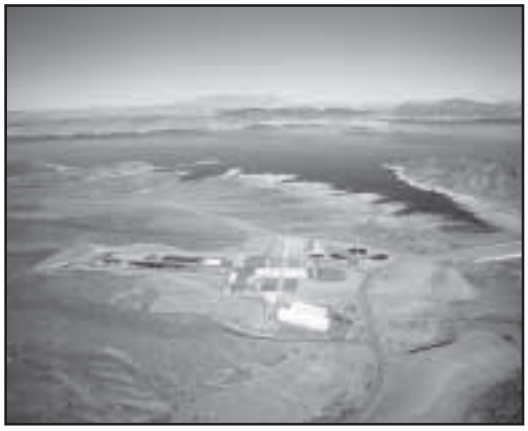

The Santa Catalina plant is one of the few desalination plants in the United States that produces water for public use. Desalination is an expensive process that uses a lot of energy. Despite its costs, there are desalination plant projects all over the world, including places like Saudi Arabia and Japan. Desalination is generally used when a community has so little access to fresh water that they are willing to pay a high price to get it. Scientists continue to research cheaper and more efficient ways to produce fresh water from ocean water.

© Macmillan/McGraw-Hill

Name _____ Date _____

Problem and Solution

- Identify the problem by looking for a conflict or an issue that needs to be resolved.
- Think about how the conflict or issue is resolved.

Write About It

Problem and Solution

1. Why can't the people of Santa Catalina island drink and use water directly from the ocean?

_____

_____

_____

_____

_____

_____

_____

2. How do the people of Santa Catalina get fresh water?

_____

_____

_____

_____

_____

_____

_____

© Macmillan/McGraw-Hill

Name _____ Date _____

CHAPTER LEVEL
Vocabulary

Earth's Water

Choose the letter of the best answer.

1. Layers of rock or soil that allow water to flow through are called

a. aquifers. **b.** lakes. **c.** reservoirs. **d.** watersheds.

2. Water that travels across land may pick up substances and become

a. filtered. **b.** fresh. **c.** polluted. **d.** precipitated.

3. A sheet of ice that moves slowly over land is a(n)

a. glacier. **b.** iceberg. **c.** ice cap. **d.** ice sheet.

4. The continuous movement of water from the Earth's surface to the air and back again is called the

a. water evaporation. **c.** water sequence.

b. water cycle. **d.** water rotation.

5. When water turns into a gas, the water is called

a. condensation. **c.** steam.

b. fresh water. **d.** water vapor.

6. A large body of salty water is called a(n)

a. estuary. **b.** lake. **c.** ocean. **d.** pond.

7. A huge slab of ice and snow that covers a very large area of land is called a(n)

a. glacier. **b.** iceberg. **c.** watershed. **d.** blizzard.

8. What do we call the area of land that drains into a specific river?

a. rain drain **c.** water drain

b. island **d.** watershed

© Macmillan/McGraw-Hill

Name _____ Date _____

Choose the letter of the best answer.

9. A medium-sized body of fresh water surround by land is a(n)

a. bay. **b.** lake. **c.** pond. **d.** stream.

10. When water vapor changes to liquid water, it

a. condenses. **b.** evaporates. **c.** freezes. **d.** precipitates.

11. Water that contains little or no dissolved salt is

a. filtered water. **c.** pure water.

b. fresh water. **d.** salt water.

12. Water from a flowing river may build up behind a dam to form a(n)

a. ocean. **b.** pond. **c.** reservoir. **d.** stream.

13. A large, flowing body of water is called a

a. lake. **b.** stream. **c.** rill. **d.** river.

14. A barrier built across a river is a

a. berm. **b.** dam. **c.** dike. **d.** wall.

15. Water that falls from the air to the ground as rain, snow, or sleet is

a. condensation. **c.** evaporation.

b. consternation. **d.** precipitation.

16. To dirty or pollute is to

a. contaminate. **b.** evaporate. **c.** precipitate. **d.** soil.

17. What kind of water has a salt concentration of about 3.5%?

a. filtered water **c.** pure water

b. fresh water **d.** salt water

© Macmillan/McGraw-Hill

Name _____ Date _____

CHAPTER LEVEL

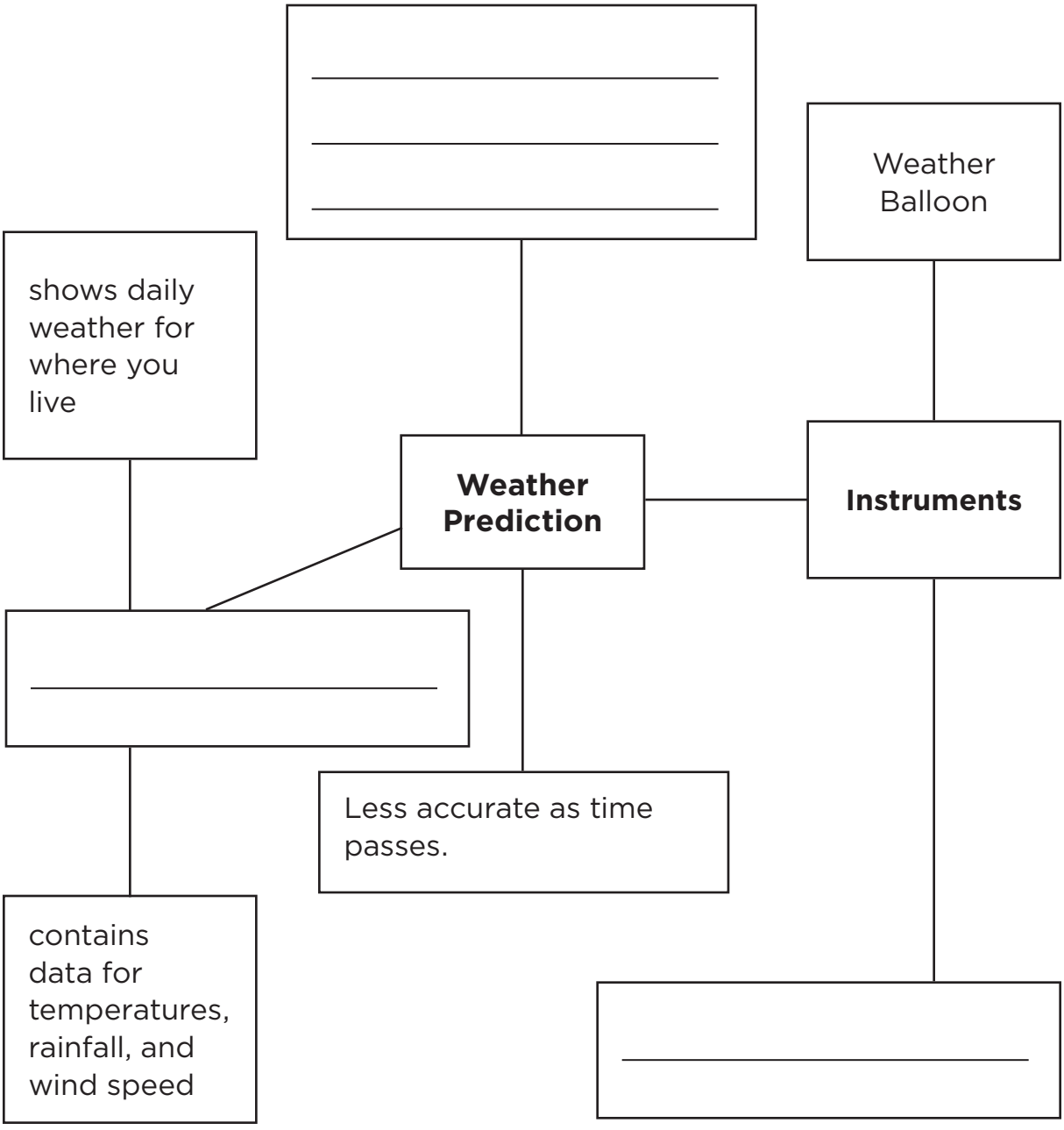

Concept Map

Earth's Weather

Complete the concept map with the information you learned about Earth's weather.

© Macmillan/McGraw-Hill

Name _____ Date _____

Strong Storms

Read the Literature feature in your textbook.

Write About It

Response to Literature This article describes the damage caused by severe rainstorms in Los Angeles. Research additional information about damage caused by severe rainstorms. Write a report about the effects of severe rainstorms. Include facts and details from this article and from your research.

© Macmillan/McGraw-Hill

Name _____ Date _____ **Outline**

Earth's Atmosphere

Use your textbook to help you fill in the blanks.

Why does air take up space?

1. Air is made of a _____ such as _____ and _____ .
2. The force of attraction between an object and Earth is called _____ .
3. The layers of gases that form around Earth are called the _____ .
4. The layer of gas closest to Earth's surface is called the _____ .
5. All of life on Earth exists in the _____ .
6. Weather occurs in the _____ because of water vapor.
7. The force put on a given area by the weight of the air above it is called _____ .

What variables can change air pressure?

8. Factors that affect air pressure are height, _____ , _____ , and _____ .
9. Air pressure is lower at the top of a mountain than at sea level because _____ above a mountain is shorter than _____ above sea level.
10. A measure of height above Earth's surface is called _____ .

© Macmillan/McGraw-Hill

Name _____ Date _____

11. How much space something takes up is called

_____ .

12. When a sealed bag is compressed, more space is available in the bag, but the air pressure _____ .

13. When air is heated, the gases speed up and

_____ .

14. When air is heated and fewer gases are in it, the air weighs _____ and the pressure

_____ .

15. Dry air exerts _____ pressure than air that has _____ .

16. Water vapor weighs _____ than most of the gases in air.

How can atmospheric pressure be measured?

17. An instrument used to measure atmospheric pressure is called a(n) _____ .

18. Scientists use two different kinds of barometers:

_____ and _____ .

19. Pilots use barometers to tell the _____ of their plane.

Summarize the Main Idea

20. How does air affect Earth's atmosphere?

_____

_____

_____

© Macmillan/McGraw-Hill

Name _____ Date _____

Vocabulary

Earth's Atmosphere

a. air pressure	**d.** barometer	**g.** troposphere
b. altitude	**e.** gravity	**h.** volume
c. atmosphere	**f.** temperature	**i.** water vapor

Match the correct letter with the description.

1. _____ An instrument used to measure air pressure.

2. _____ Layers of gases that form around Earth.

3. _____ The force of attraction between an object and Earth.

4. _____ A measure of height above Earth's surface.

5. _____ The layer of gas closest to Earth.

6. _____ The force put on a given area by the weight of the air above it.

Choose three words from the word box above that complete the sentence.

7–9. Variables that can change air pressure are height,

_____ , _____ , and

_____ .

© Macmillan/McGraw-Hill

Cloze Test

Name _____ Date _____

Earth's Atmosphere

air pressure	gases	troposphere	volume
altitude	mercury	temperature	water vapor
aneroid	nitrogen	all life on Earth	
Earth	oxygen		

Fill in the blanks.

Air has weight, takes up space, and exerts pressure. Air is made up of a mixture of gases that includes _____ and _____ . Gravity attracts _____ in the air and forms layers around _____ . The layer of gases closest to Earth's surface is called the _____ . This layer is where _____ exists and where _____ is found. When the gravity of Earth gives these gases weight, it causes the gases to push against other objects. This weight of air is called _____ or atmospheric pressure. Air pressure can change because of four variables: _____ , _____ , _____ , and the amount of water vapor. Two instruments used to measure atmospheric pressure are the _____ and the _____ barometers. These barometers are useful tools for weather forecasters to measure atmospheric pressure and for pilots to measure altitude.

© Macmillan/McGraw-Hill

Name _____ Date _____ **Outline**

Air Currents and Wind

Use your textbook to help you fill in the blanks.

Why are temperatures different around the world?

1. The Sun heats Earth's atmosphere and surface _____ .
2. That is because the shape of Earth looks like a _____ or ball.
3. Sunlight strikes Earth in a circle at _____ .
4. Sunlight strikes Earth above or below the equator in the shape of a(n) _____ .
5. Areas farther north or south of the equator receive _____ from sunlight.
6. Areas closer to the equator receive _____ and _____ .

What makes air move?

7. Air moves from where the pressure is _____ to where the pressure is _____ .
8. During the day, _____ heats up faster than _____ .
9. When air moves from land to water, it is called a(n) _____ .
10. When air moves from water toward land, it is called a(n) _____ .

© Macmillan/McGraw-Hill

Name _____ Date _____

11. Land and water temperature changes cause differences in _____ .

12. The flow of air in a loop caused by differences in temperature and pressure is called a(n) _____ .

How are winds that flow around the world produced?

13. When ships sailed from Europe to the Americas, they took advantage of winds that blew from _____ to _____ .

14. Captains learned that these winds were found in bands between the _____ and _____ .

15. Winds between 30°N latitude and 30°S latitude became known as _____ .

16. Latitude is a measure of how far _____ or _____ a place is from the equator.

17. Trade winds are part of a system of winds called _____ .

18. Air does not move straight north or south because of _____ .

Summarize the Main Idea

19. How do the shape and rotation of Earth cause uneven heating?

_____

_____

_____

_____

© Macmillan/McGraw-Hill

Name _____ Date _____

Vocabulary

Air Currents and Wind

a. air pressure	**d.** global winds	**g.** sea breeze
b. convection current	**e.** land breeze	**h.** sphere
c. equator	**f.** latitude	**i.** trade winds

Match the correct letter with the description.

1. _____ Winds that cover the world.

2. _____ Winds between 30°N latitude and 30°S latitude.

3. _____ Cool air that moves from land to water.

4. _____ Flow of air in a loop.

5. _____ A three-dimensional shape that looks like a ball.

6. _____ The force put on a given area by the weight of the air above it.

7. _____ A measure used north or south of the equator.

8. _____ Air that moves over water toward land.

9. _____ An imaginary line that runs around Earth's middle.

© Macmillan/McGraw-Hill

 Name _____ Date _____

Air Currents and Wind

at the equator	higher	lower
convection current	in curved paths	
differences in air pressure	less heat from sunlight	

Fill in the blanks.

The Sun warms the surface of Earth and the air above it. Sunlight strikes Earth most directly _____ . Because Earth's surface is curved, the surface north or south of the equator receives _____ . Throughout the day, land and water temperature change causing _____ . Air moves from where pressure is _____ to where the pressure is _____ . The flow of air in a loop caused by differences in temperature and pressure is called a(n) _____ . It takes the form of a wind or a breeze. Winds move around the world _____ , not straight north or south. These global winds are predictable, blow steadily, and blow over long distances.

© Macmillan/McGraw-Hill

Name _____ Date _____ **Outline**

Oceans and Air Temperature

Use your textbook to help you fill in the blanks.

How do oceans affect temperature on land?

1. In the summer, the air temperature over the _____ does not change significantly, while the air temperature over _____ warms very rapidly.
2. In the winter, the air temperature over the _____ will be warmer than the air temperature over the _____ .
3. The average weather conditions of a place or region throughout the year is called its _____ .
4. In addition to average temperatures and average rainfall, climate includes _____ and _____ .

How do the oceans move heat from one place to another?

5. An ongoing movement of ocean water is called a(n) _____ .
6. Two examples of ocean currents are the _____ and the _____ .
7. Currents affect the _____ and the _____ of the land in their paths.
8. Weather in the form of rain, snow, hail, or sleet is called _____ .

© Macmillan/McGraw-Hill

Name _____ Date _____

9. When water takes in heat, it _____ .

10. The opposite of evaporation is _____ .

11. Because condensation releases heat, the land under the air gets _____ .

12. A cold ocean current means less _____ in the air and less _____ .

How does ocean temperature affect weather?

13. Winds off the coast of South America near the equator normally blow _____ .

14. An abnormal, warmer current of water off the coast of Peru that happens every 2–7 years is called _____ .

15. ENSO is an acronym for _____ .

16. Another word for a movement back and forth is called _____ .

17. During an El Niño, winds drag ocean water causing _____ , _____ , and _____ along the west coasts of North and South America.

Summarize the Main Idea

18. What determines the weather conditions and climate of land?

_____

_____

_____

_____

© Macmillan/McGraw-Hill

Name _____ Date _____

Vocabulary

Oceans and Air Temperature

a. climate	**d.** Labrador Current	**g.** humidity
b. condensation	**e.** ENSO	**h.** oscillation
c. current	**f.** evaporation	**i.** precipitation

Match the correct letter with the description.

1. _____ Current of water moving from the North Pole toward the equator.

2. _____ Weather in the form of rain, snow, sleet, or hail.

3. _____ An acronym for El Niño/Southern Oscillation.

4. _____ The process of water releasing heat.

5. _____ A movement back and forth.

6. _____ The average weather conditions of a region throughout the year.

7. _____ The process of changing water into vapor or gas.

8. _____ Moisture in the air.

9. _____ An ongoing movement of ocean water.

© Macmillan/McGraw-Hill

Cloze Test

Name _____ Date _____

Oceans and Air Temperature

currents	Labrador Current	oceans
El Niño	loses heat	precipitation
Gulf Stream	moderate	

Fill in the blanks.

The ocean water influences weather and weather patterns of nearby land. Water absorbs heat more slowly than land does; it also _____ more slowly than land does. Oceans keep temperatures _____ . Differences between temperatures near the equator and temperatures near the poles would be much greater if Earth had no _____ . Oceans move heat from one place to another by _____ . One ocean current that circulates warm water along the Atlantic coast is the _____ . A cold ocean current along the eastern coast of Canada is the _____ . Ocean currents affect the amount of _____ , or rain and snow, in an area. _____ in the Pacific Ocean is a good example of the way that ocean temperature affects weather. As a result of El Niño, California experienced heavy rains and storms, and Australia and Southwest Asia experienced very dry weather conditions in 1997–1998.

© Macmillan/McGraw-Hill

Name _____ Date _____ **Outline**

Severe Weather

Use your textbook to help you fill in the blanks.

What causes severe weather?

1. A large region of air that has a similar temperature and amount of moisture is called a(n) _____ .
2. Changes in weather occur when one air mass meets _____ .
3. The boundary marking the edge of the oncoming air mass is called a(n) _____ .
4. A cold front brings _____ and _____ air, while a warm front usually brings warm air and _____ .

What causes thunderstorms?

5. The spark caused when the electricity in a thunderhead discharges is called _____ .
6. The sound of thunder is caused by the heat of a lightning bolt making the air _____ violently.

What causes tornadoes?

7. When warm air moves upward in a thunderhead, it creates a zone of _____ .
8. When an area of low pressure air is surrounded by high pressure air, it is called a(n) _____ .
9. When the tip of the funnel cloud touches the ground, it becomes a(n) _____ .

© Macmillan/McGraw-Hill

Name _____ Date _____

10. The area with the worst and most frequent tornadoes is known as _____ .

11. Ideal weather conditions for tornadoes are in places where cold, dry air from _____ meets warm, moist air from _____ .

What are hurricanes?

12. A large, swirling storm with low pressure at its center is called a(n) _____ .

13. In the northern hemisphere, the air in a hurricane spins _____ .

14. The rotation of hurricanes is related to the _____ .

15. From space, a hurricane looks like a spiral of clouds with a hole in its middle, also known as the _____ .

16. Hurricanes create huge waves and a bulge of water in the ocean called a(n) _____ .

17. Both _____ and _____ are types of cyclones because they are storms with a low pressure closure that make _____ .

Summarize the Main Idea

18. What causes unsettled weather and storms to brew?

_____

_____

_____

_____

© Macmillan/McGraw-Hill

Name _____ Date _____

Vocabulary

Severe Weather

a. air mass	**d.** front	**g.** monsoon	**i.** thunderstorm
b. cyclone	**e.** hurricane	**h.** storm surge	**j.** tornado
c. drought	**f.** low pressure closure		

Match the correct letter with the description.

1. _____ A long period without rain, or very little rain.

2. _____ A funnel-shaped low pressure closure.

3. _____ The boundary that marks air masses with different temperatures and moisture.

4. _____ Any storm with a circular wind pattern and a low pressure closure.

5. _____ A rainstorm that produces lightning and thunder.

6. _____ A large region of air that has a similar temperature and amount of moisture.

7. _____ A large swirling storm with low pressure in its center and wind gusts of more than 75 miles per hour.

8. _____ A storm with heavy rains that may cause flooding, mudslides, or landslides.

9. _____ A bulge of water created by large waves in the ocean.

10. _____ An area of low pressure that is surrounded by higher air pressure.

© Macmillan/McGraw-Hill

Cloze Test

Name _____ Date _____

Severe Weather

cold	fronts	thunderstorms
drought	hurricanes	tornadoes
eye	monsoon	warm

Fill in the blanks.

Storms and severe weather occur when air masses collide. Air masses can be _____ and moist, or _____ and dry. Unsettled weather and storms form at the boundaries of air masses called _____ . Rainstorms with thunder and lightning are called _____ . Given the right weather conditions, thunderstorms can turn into _____ . Thunderstorms with wind speeds over 75 miles per hour can turn into _____ over the Atlantic Ocean. The fastest winds and heaviest rains are near the center of the storm called the _____ of the hurricane. Another type of severe weather that can bring heavy rains with flooding and mudslides is called a(n) _____ . The opposite of too much rain is too little or no rain, which causes a(n) _____ . Even fog can cause severe weather, especially when it interferes with safety at airports and on highways.

© Macmillan/McGraw-Hill

Name _____ Date _____ **Writing**

Severe Weather

Read the Writing in Science feature in your textbook.

Write About It

Narrative Writing Write a personal narrative about a storm, mudslide, or other severe weather condition that you have experienced. Use a clear sequence of events to tell what happened and what you did.

Planning and Organizing

Chronological order, or time order, is the order in which events occur from first to last. It's a good way to organize a personal narrative. Help Cody organize her narrative. Number her sentences to show time order. Write 1 by the sentence that should come first, 2 by the sentence that should come next, and so on. The last sentence should be numbered 4.

1. Next the clouds seemed to open and heavy snow began falling. _____
2. The blowing snow combined with the falling snow to create a ferocious storm. _____
3. Then, the sky began to darken as heavy clouds formed. _____
4. At first, it seemed a beautiful day on the mountain. _____

Now write five sentences you could use in your own personal narrative. Arrange them in chronological order.

1. _____
2. _____
3. _____
4. _____
5. _____

© Macmillan/McGraw-Hill

Name _____ Date _____

Now write your first draft on a separate sheet of paper. Tell the events in chronological order. Use the details to describe the setting and bring the events alive for the reader. End with a satisfying conclusion.

Revising and Proofreading

Here are sentences from Cody's personal narrative. She used too many short, choppy sentences. Combine them to make her writing stronger.

1. During a blizzard, there are high winds. There is also driving snow.

_____

2. Often, you can't see anything for up to a quarter of a mile. This condition can last for over three hours.

_____

_____

3. The sky began to darken. The winds began to blow. It all happened suddenly.

_____

Now revise and proofread your own narrative. Ask yourself:

- Have I used the "I" point of view throughout?
- Have I used adjectives or verbs that make my description of the setting vivid?
- Have I organized my sentences in time order?
- Have I combined any short, choppy sentences?
- Have I corrected any grammar problems?
- Have I corrected any spelling, capitalization, and punctuation problems?

© Macmillan/McGraw-Hill

Name _____ Date _____ **Outline**

Predicting the Weather

Use your textbook to help you fill in the blanks.

Who needs to know what the weather will be?

1. To _____ is to make your best prediction before the event happens.

2. Variables such as _____ and _____ help weather forecasters improve the accuracy of their predictions.

3. A meteorologist is a scientist who specializes in the study of Earth's _____ and _____ .

Why do meteorologists use weather maps?

4. A weather map shows the weather in a specific _____ at a specific _____ .

5. _____ on a weather map may show you wind speed, cloud cover, air temperature, and precipitation for a specific area.

What do highs and lows tell you?

6. Winds in a low-pressure system turn in a _____ direction in the northern hemisphere.

7. A high-pressure system is a large mass of air with the highest air pressure in the _____ , with winds blowing _____ from the center.

8. High-pressure winds also turn to the _____ because of the rotation of Earth.

© Macmillan/McGraw-Hill

Name _____ Date _____

9. Wind in a high-pressure system turns in a _____ direction.

10. Low-pressure systems usually bring _____ and _____ weather.

11. Moisture held in a low pressure air mass _____ and cools as it rises bringing precipitation.

What do weather fronts tell you?

12. Warm and cold fronts are the leading edges of _____ and can tell you what the weather is going to be like in the _____ .

13. Jet stream winds can reach speeds of _____ kilometers, or _____ miles per hour and higher.

14. Jet streams blow from _____ to _____ , so almost all weather fronts in North America move in the same direction.

How do weather forecasters collect data?

15. Meteorologists use _____ on Earth's surface, in the sky, and in space to forecast the weather.

Summarize the Main Idea

16. Briefly explain why weather maps are important and what resources are used to forecast the weather.

_____

_____

_____

_____

© Macmillan/McGraw-Hill

Name _____ Date _____

Vocabulary

Predicting the Weather

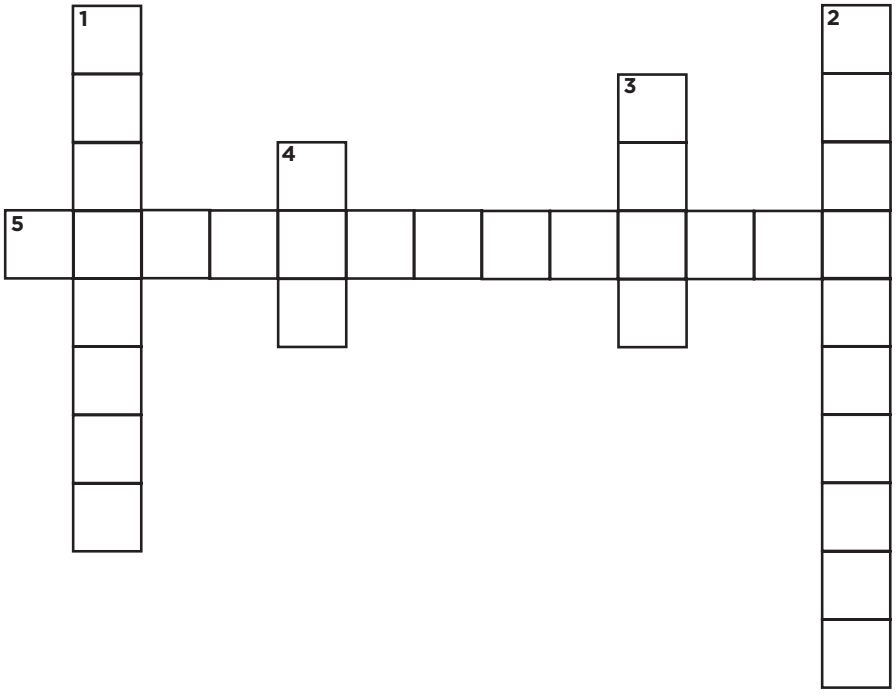

Use the clues below to help you fill in the crossword puzzle.

forecast

high

low

meteorologist

weather map

Across

5. A scientist who specializes in the study of Earth's atmosphere and weather.

Down

1. To make your best prediction before the event happens.

2. This item shows the weather in a specific area at a specific point in time.

3. Air pressure where the air moves in a clockwise direction.

4. Air pressure where the air moves in a counterclockwise direction.

© Macmillan/McGraw-Hill

Cloze Test

Name _____ Date _____

Predicting the Weather

forecasts	reliable	space	weather maps
pilots	sky	surface	

Fill in the blanks.

Meteorologists do not use crystal balls to predict the weather's future. Instead, they make _____ using instruments on Earth's _____ , in the _____ , and in _____ to gather data about changes in Earth's atmosphere. Weather forecasts help _____ take off and land their planes safely. Most 12- to 24-hour forecasts are more _____ than long-term forecasts. _____ show the weather in a specific area at a specific point in time. Weather fronts lead air masses such as high- and low-pressure systems and help meteorologists predict the weather.

© Macmillan/McGraw-Hill

Name _____ Date _____ **Reading**

Museum Mail Call

Scientists at the American Museum of Natural History study the natural world and the people who live in it. They collect stories and objects from people around the world. Read these letters to find out how weather affects children in different countries at the same time of the year.

June 13

Dear Museum Scientists,

Hola! (That's "hello" in Spanish.) It's the dry season here in Palmdale right now and it's muy caliente — very hot! We haven't had rain in weeks.

It's usually hot and dry here from May to November. We don't have a lot of water, so it has to be piped in from other areas. People have to watch how much water they use. Restaurants only serve water to people who ask for it.

Some people plant cacti and shrubs around their home. These plants need a lot less water than a thick, green lawn. I planted jalapeño peppers with mi hermana, my sister. We water the plants in the evening. That way the hot sun won't dry up all of the water.

Carlos

June 23

Dear Museum Scientists,

The gío múa, or monsoons, have brought wet weather to our land. Everything here is soaked! Our monsoon season lasts from May to October. Many inches of rain can fall during heavy storms. But the storms only last for about an hour each day. It's very hot, so we don't mind getting wet. It's actually a lot of fun, and we dry off right away.

Our farm is near the Mekong River. Water floods our rice fields and helps the rice grow. It's hard work walking through the swampy ground. We carry the rice with quang ganh. These are baskets that we balance on the end of a pole.

People here are used to a lot of water. We build our homes on stilts so the water won't get in. We ride boats down the river and sell our rice on a floating market. Some years, there is more water than we expect!

Vang

© Macmillan/McGraw-Hill

Name _____ Date _____

Compare and Contrast

- To compare, look for similarities, or things that are the same.
- To contrast, look for differences, or things that are not the same.

Write About It

Compare and Contrast

1. How is the weather in Palmdale compared to the weather near the MeKong River?

_____

_____

_____

_____

_____

2. What activity do both Carlos and Vang do?

_____

_____

_____

_____

_____

© Macmillan/McGraw-Hill

Name _____ Date _____

Earth's Weather

Choose the letter of the best answer.

1. A rotating funnel-shaped cloud is a(n)

a. dust devil **b.** hurricane **c.** tornado **d.** water spout

2. A long period with little or no rain is a(n)

a. cyclone **b.** drought **c.** heat wave **d.** monsoon

3. What instrument is used to measure atmospheric pressure?

a. anemometer **b.** barometer **c.** psychrometer **d.** wind vane

4. A large region of air with a similar temperature and amount of moisture is a(n)

a. air mass **b.** air pressure **c.** atmosphere **d.** front

5. Winds which blow in bands between 30°N latitude and 30°S latitude are the

a. banded winds **c.** trade winds

b. east winds **d.** west winds

6. An ongoing movement of ocean water is a(n)

a. current **b.** swell **c.** tide **d.** wave

7. Intense seasonal winds that can bring a lot of rain are

a. cyclones **c.** monsoons

b. hurricanes **d.** thunderstorms

8. Layers of gases around Earth make up the

a. atmosphere **c.** stratosphere

b. climate **d.** troposphere

© Macmillan/McGraw-Hill

Name _____ Date _____

Choose the letter of the best answer.

9. A storm with a low-pressure closure that forms a circular wind pattern is a(n)

a. current **b.** cyclone **c.** monsoon **d.** thunderstorm

10. What contains data that is used to predict weather?

a. barometer **b.** meteorologist **c.** front **d.** weather map

11. What is the force put on a given area by the air above?

a. air pressure **b.** atmosphere **c.** trade wind **d.** troposphere

12. The boundary between air masses with different temperatures and pressures is called a(n)

a. atmosphere **c.** forecast

b. convection current **d.** front

13. What do we call the average weather conditions of a place throughout the year?

a. average weather **c.** current

b. climate **d.** meteorology

14. A large, swirling storm that forms over the Atlantic Ocean is a(n)

a. convection current **c.** hurricane

b. thunderstorm **d.** tornado

15. A weather prediction before it happens is a(n)

a. forecast **b.** guess **c.** hypothesis **d.** meteorologist

16. What do we call a measure of height above Earth's surface?

a. altitude **b.** attitude **c.** latitude **d.** longitude

© Macmillan/McGraw-Hill

Name _____ Date _____

CHAPTER LEVEL

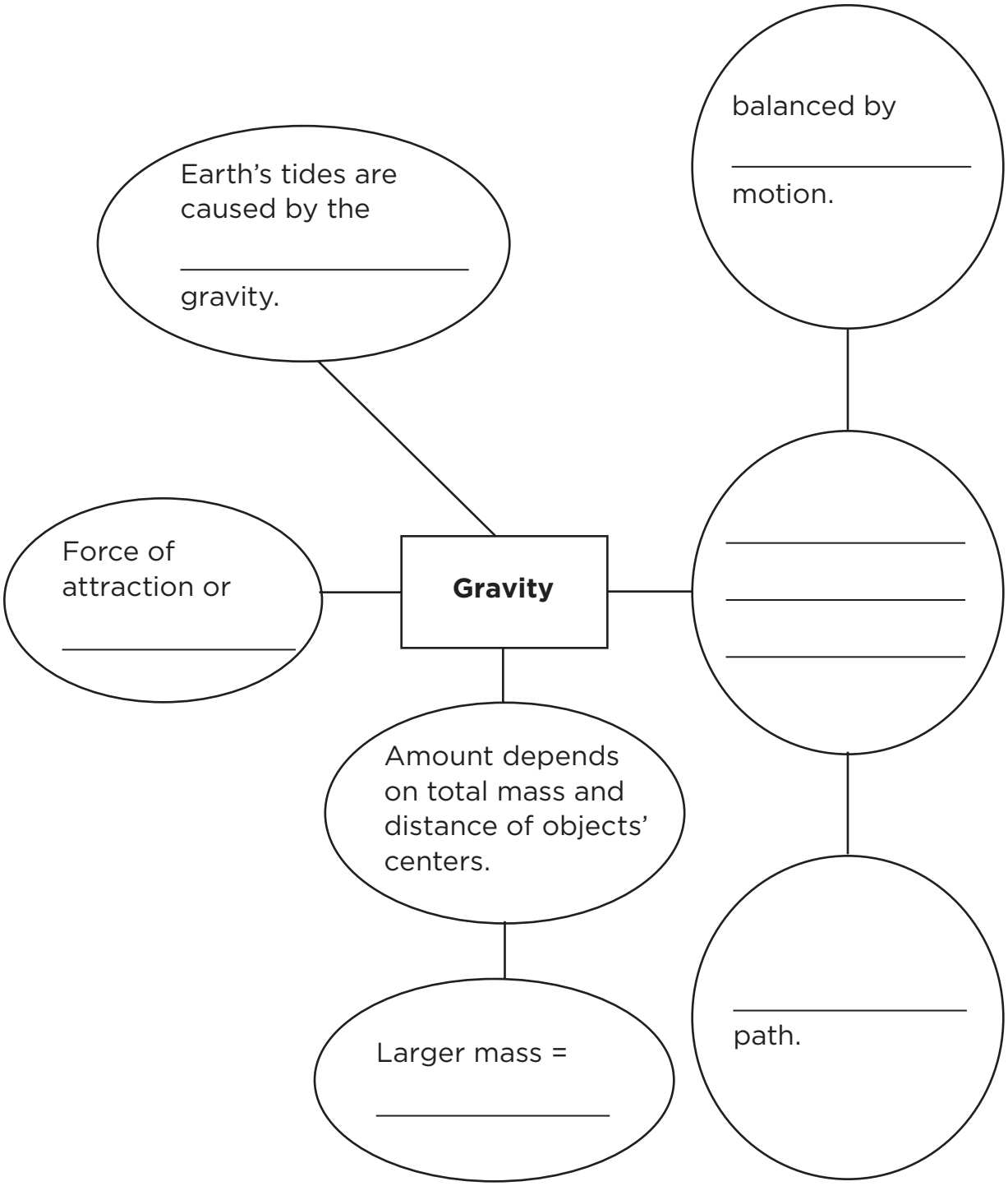

Concept Map

The Solar System

Complete the concept map with the information you learned about the Solar System.

© Macmillan/McGraw-Hill

Name _____ Date _____

Stopping By a Planet on a Snowy Evening

Read the Literature feature in your textbook.

Write About It

Response to Literature The space traveler in this poem cannot tell where he or she is. Write a fictional narrative as if you were the space traveler in this poem and were landing on this planet.

© Macmillan/McGraw-Hill

Name _____ Date _____ **Outline**

The Sun

Use your textbook to help you fill in the blanks.

What is the Sun?

1. A _____ is an object that produces its own light energy.
2. If the Sun were a hollow ball, more than a _____ Earths could fit in it.
3. The mass of the Sun can be calculated if we know the _____ it takes a planet to make one trip around the Sun and the _____ between the planet and the Sun.

What are the parts of the Sun?

4. The Sun is made up of two very light gases, _____ and helium.
5. A _____ is a burst of heat and energy that stretches from the surface of the Sun into space.
6. Dark spots that appear on the surface of the Sun are called _____ .

How does the Sun produce energy?

7. Einstein's equation for mass and energy is _____ .
8. Einstein's equation tells us that a little bit of mass can be changed into a lot of _____ .
9. The smashing together of atoms is called _____ .

© Macmillan/McGraw-Hill

Name _____ Date _____

What are asteroids and comets?

10. A(n) _____ is a rock that revolves around the Sun.

11. A(n) _____ is a mixture of ice, dust, and rock that circles the Sun.

12. The glowing ball of gases and dust that form around a comet is called a _____ .

13. The Sun's _____ shapes the comet into a shimmering tail that can stretch out millions of kilometers.

What are meteoroids, meteors, and meteorites?

14. Particles outside Earth's atmosphere are called _____ .

15. The particles that enter Earth's atmosphere are called _____ .

16. When a meteor reaches Earth's surface, it is called a(n) _____ .

Summarize the Main Idea

17. How does Einstein's theory, $E = mc^2$, explain the relationship between energy and mass?

_____

_____

_____

_____

_____

_____

_____

© Macmillan/McGraw-Hill

Name _____ Date _____

Vocabulary

The Sun

a. asteroid	**d.** fusion	**g.** meteors	**j.** sunspots
b. comet	**e.** meteorites	**h.** solar flare	
c. Einstein	**f.** meteoroids	**i.** star	

Match the correct letter with the description

1. _____ Burst of heat and energy that stretches from the surface of the Sun into space.

2. _____ A rock that revolves around the Sun.

3. _____ Scientist that discovered an equation between energy and mass.

4. _____ Particles in Earth's atmosphere that streak through the sky.

5. _____ Dark spots that appear occasionally on the surface of the Sun.

6. _____ The smashing together of atoms.

7. _____ A mixture of ice, dust, and rock that circles around the Sun.

8. _____ Particles outside of Earth's atmosphere.

9. _____ An object that produces its own heat and light energy.

10. _____ Shooting stars that reach Earth's surface.

© Macmillan/McGraw-Hill

Cloze Test

Name _____ Date _____

The Sun

asteroid	$E = mc^2$	heat	light
aurora borealis	energy	helium	mass
comet	fusion	hydrogen	

Fill in the blanks.

The Sun is the largest object in the solar system. The Sun is a star, meaning that it produces its own _____ and _____ energy. It is a large sphere made up of mostly two gases, _____ and _____ . Solar flares release energy into space that produces lights in Earth's sky called _____ . Einstein discovered the equation to show the relationship between energy and _____ . The equation _____ tells us that a little bit of mass can be changed into a lot of _____ . Inside the Sun, hydrogen atoms smash together causing _____ . This makes the larger atom, helium. An _____ is a rock that revolves around the sun. A _____ is a mixture of ice, dust, and rock that circles the Sun. The Sun is an amazing star!

© Macmillan/McGraw-Hill

Name _____ Date _____ **Outline**

The Structure of the Solar System

Use your textbook to help you fill in the blanks.

How is the solar system organized?

1. The _____ is a system of objects around the Sun.

2. The first four planets nearest to the Sun, _____ , _____ , _____ , and _____ have rocky surfaces.

3. The next four planets are called _____ .

How do we learn about the solar system?

4. A _____ is a device that uses lenses to focus light in a certain way so distant objects can be seen.

5. Scientists on Earth build telescopes on top of _____ so the atmosphere doesn't interfere with what they can see.

6. _____ have walked on Earth's Moon.

What are the moons of the solar system?

7. A moon is an object that _____ another planet.

8. A moon is also called a _____ .

9. When objects in space collide, the impact forms a _____ or hole.

© Macmillan/McGraw-Hill

Name _____ Date _____

10. The rock on the surface of the Moon is _____ than the rock underneath.

11. Earth's _____ burns up most objects before they can land on Earth's surface.

12. There is no _____ or water on the Moon to wear away the edges of the craters.

Summarize the Main Idea

13. Why can we see the craters of the Moon so clearly from Earth?

_____

_____

_____

_____

_____

_____

_____

_____

_____

_____

_____

_____

_____

_____

_____

_____

_____

© Macmillan/McGraw-Hill

Name _____ Date _____

Vocabulary

The Structure of the Solar System

a. artificial satellites	**d.** Earth	**g.** solar
b. astronauts	**e.** Galileo	**h.** solar system
c. crater	**f.** satellite	**i.** telescope

1. _____ the system of objects around the Sun

2. _____ the only planet that can support life

3. _____ the scientist who discovered moons circling around Jupiter

4. _____ people who travel in a spacecraft

5. _____ a hole formed when two objects in space collide

6. _____ means "of the sun"

7. _____ a device that uses lenses to focus light so distant objects can be seen

8. _____ a man-made object that circles Earth and provides weather information and is part of a communication system

9. _____ any object in space that circles another object

© Macmillan/McGraw-Hill

Cloze Test

Name _____ Date _____

The Structure of the Solar System

9	hydrogen	solar
140	moon	telescope
Earth	revolve	rocky

Fill in the blanks.

The Sun is the center of our solar system. The word _____ means "of the Sun." Our solar system includes _____ planets and _____ moons. The first four planets have _____ surfaces. The next four planets are called gas giants because they are mostly made up of _____ and helium gases. _____ is the only planet that can support life. In 1610, Galileo used a _____ to discover moons circling around Jupiter. Galileo's theory showed that everything in the solar system did not _____ around the Earth but the Sun instead. A _____ is an object that circles around a planet. Jupiter has at least sixty-three moons!

© Macmillan/McGraw-Hill

Name _____ Date _____ **Outline**

Gravity and Orbit

Use your textbook to help you fill in the blanks.

What is gravity?

1. Gravity is a _____ , or pull, between any two objects due to their mass.
2. Mass is a measure of the _____ in an object.
3. Gravity acts over _____.
4. The pull of gravity between Earth and the Sun acts across _____ kilometers of space.

What affects the force of gravity?

5. As the _____ of an object increases, the force of gravity increases.
6. As the distance between two objects increases, the force of gravity between them _____ .
7. A truck weighs more than a car because the truck's _____ is greater than the car's.

What keeps objects in orbit?

8. Planets are held in their orbits by the _____ between them.
9. As a planet orbits the Sun, it tends to _____ toward the Sun, but at the same time, its _____ tends to make it move away from the Sun.

© Macmillan/McGraw-Hill

Name _____ Date _____

10. The effect of these two motions makes the planets move in a _____ called an ellipse.

What causes the tides?

11. The pull of gravity from the Sun and the Moon cause a _____ or bump in the surface of the Earth.

12. Gravitational pull of the Sun and Moon causes the _____ , or the rise and fall of the ocean's surface.

13. When the Sun and Moon line up and pull in the same direction, higher high tides and lower low tides, called _____ result.

14. Smaller tides, or _____ come when the Sun and Moon pull in different directions and their pulls partly cancel each other.

Summarize the Main Idea

15. What is gravity, and how does it affect planets and oceans?

_____

_____

_____

_____

_____

_____

_____

© Macmillan/McGraw-Hill

Name _____ Date _____

Vocabulary

Gravity and Orbit

a. ellipse	**d.** mass	**g.** spring tides
b. forward speed	**e.** neap tides	**h.** tide
c. gravity	**f.** orbit	

Fill in the blanks.

1. _____ The force of attraction, or pull, between any two objects due to their mass.

2. _____ A measure of the amount of matter in an object.

3. _____ Tends to make a planet move away from the Sun.

4. _____ A closed curve that is shaped something like a chicken egg.

5. _____ The path an object takes around another object, as planets do around the Sun and moons do around their planets.

6. _____ The rise and fall of the ocean's surface.

7. _____ Higher high tides and lower low tides.

8. _____ The tides with the smallest range, more moderate tides.

© Macmillan/McGraw-Hill

Cloze Test

Name _____ Date _____

Gravity and Orbit

decreases	increases	orbit
distance	mass	tides
gravity	more	

Fill in the blanks.

The force that keeps people from floating off into space also helps keep planets in their orbits, and causes oceans to rise and fall. _____ is the force of attraction, or pull, between any two objects that have mass. Two things determine the strength of gravity between two objects: their total _____ and how far apart they are. A person weighs _____ on Earth than on the Moon because Earth has a greater mass than the Moon. As the total mass increases, the force of gravity _____ . That same person would weigh more on Earth than in a spaceship 1000 miles above Earth because of the greater _____ from Earth's center. As the distance between objects increases, the force of gravity between them _____ . The massive gravity of the Sun pulls planets toward it. However, the forward speed of planets tend to make them move away from the Sun. Those two effects make planets _____ in a curved path. The gravitational effect of the Sun and the Moon causes the _____ to rise and fall.

© Macmillan/McGraw-Hill

Voyager Discoveries

In 1977, NASA launched the Voyager Interstellar Mission to explore Jupiter, Saturn, Uranus, Neptune, and their moons. The trip had to be very precisely planned. Speeds and distances had to be accurately calculated. The two *Voyager* spacecraft had to be close enough to each planet to collect data and to get a pull from that planet's gravity in order to be propelled toward their next destination. At the same time, the spacecraft had to be far enough away from the planets that they would not go into orbit around them. All of NASA's careful planning worked. The *Voyager* mission has provided scientists with new and closer looks at our farthest neighbors.

Voyager Spacecraft Travel

Jupiter – 1979:

Images show Jupiter's rings. Volcanic activity is observed on Io, one of Jupiter's moons.

Saturn – 1980-91:

Scientists get a close look at Saturn's rings. They contain structures that look like spokes or braids. Scientists observed that Titon, one of Saturn's moons, has a thin atmosphere and active geyser-like landforms.

Uranus – 1986:

Scientists discover the dark rings around Uranus. They also see 10 new moons, bringing Uranus's total to 15 moons. *Voyager* sends back detailed images and data on the planet, its moons, and dark rings.

Neptune – 1989:

Large storms are seen on the planet. One of these storms is Neptune's Great Dark Spot. Neptune was originally thought to be too cold to support this kind of weather.

After observing these planets, the *Voyager* spacecraft keep traveling. They are the first human-made objects to go beyond the heliosphere. The heliosphere is the region of space reached by the energy of our Sun. It extends far beyond the most distant planets in the Solar System.

© Macmillan/McGraw-Hill

Name _____ Date _____

Cause and Effect

- Look for the reason why something happens to find a cause.
- An effect is what happens as a result of a cause.

Write About It

Cause and Effect

1. What would cause the *Voyager* spacecraft to be propelled toward their next destination?

_____

_____

_____

_____

_____

_____

_____

2. What was an effect of the *Voyager* mission?

_____

_____

_____

_____

_____

_____

_____

© Macmillan/McGraw-Hill

Name _____ Date _____ **Writing**

What would happen if gravity went away?

Read the Writing in Science feature in your textbook.

Write About It

Explanatory Writing You know that the pull of gravity keeps everything on Earth from floating off into space. Look at the picture on page 326 of your textbook. Explain what would happen if gravity suddenly stopped working.

Planning and Organizing

Explanatory writing requires you to organize your ideas in chronological or time order. When Luis planned to make a mobile to represent the solar system, he needed to list the steps in sequence. Here are some steps that he wrote, number them from 1 to 5 with 1 being the first step.

1. Next, cut out the circles. Punch a hole at the top. _____

2. Then, thread the string through the hole in each circle. Attach it to a coat hanger. Finally, paste a cutout of the Sun onto the coathanger. _____

3. First, look at the sizes of the planets in comparison to each other. _____

4. After that, use string to represent how far each planet is from the Sun. _____

5. Then, use a compass to draw circles on cardboard to represent each planet. Make sure each circle represents the relative size of each planet. Color each planet and write its name. _____

© Macmillan/McGraw-Hill

Name _____ Date _____

Now write the first draft of your composition. Begin with a paragraph that establishes your topic and briefly describes the important ideas. Then describe the events that occur in chronological order. End with a short summary of the events and how they relate to your topic.

Now revise and proofread your instructions. Ask yourself:

- Have I explained the topic and described the important ideas?
- Have I described the events in time order?
- Have I provided clear descriptions of the events?
- Have I corrected all grammar errors?
- Have I corrected all errors in spelling, punctuation, and capitalization?

© Macmillan/McGraw-Hill

Name _____ Date _____

CHAPTER LEVEL
Vocabulary

The Solar System

Choose the letter of the best answer.

1. Any object in space that circles another object is a(n)

a. asteroid. **b.** comet. **c.** planet. **d.** satellite.

2. The rise and fall of the ocean's surface is a(n)

a. ellipse. **b.** fusion. **c.** tide. **d.** trembler.

3. The system of objects around the Sun is the

a. galaxy.
b. planets.
c. solar system.
d. universe.

4. What are bursts of heat and light energy that extend from the surface of the Sun?

a. solar bursts.
b. solar flares.
c. solar radiation.
d. solar winds.

5. A device that uses lenses to focus light so that distant objects can be seen is a(n)

a. magnifying lens.
b. microscope.
c. telegraph.
d. telescope.

6. A closed, curved orbit shaped something like an egg is a(n)

a. ellipse.
b. circle.
c. revolution.
d. rotation.

© Macmillan/McGraw-Hill

Name _____ Date _____

Choose the letter of the best answer.

7. A mixture of ice, dust, and rock that circles the Sun is a(n)

a. asteroid. **b.** comet. **c.** meteorite. **d.** meteoroid.

8. What do we call an object that produces its own heat and light energy?

a. asteroid **b.** comet **c.** planet **d.** star

9. The force of attraction between two objects due to their mass is

a. fission. **b.** fusion. **c.** gravity. **d.** magnetism.

10. What do we call the smashing together of atoms in the Sun?

a. fission

b. fusion

c. solar flare

d. solar wind

11. A rock that orbits the Sun, and lies in a belt between Mars and Jupiter is a(n)

a. artificial satellite.

b. comet.

c. meteorite.

d. asteroid.

12. Meteoroids that are caught by Earth's gravity and fall through its atmosphere are called

a. meteors.

b. stars.

c. comets.

d. rocks.

© Macmillan/McGraw-Hill

Name _____ Date _____

CHAPTER LEVEL

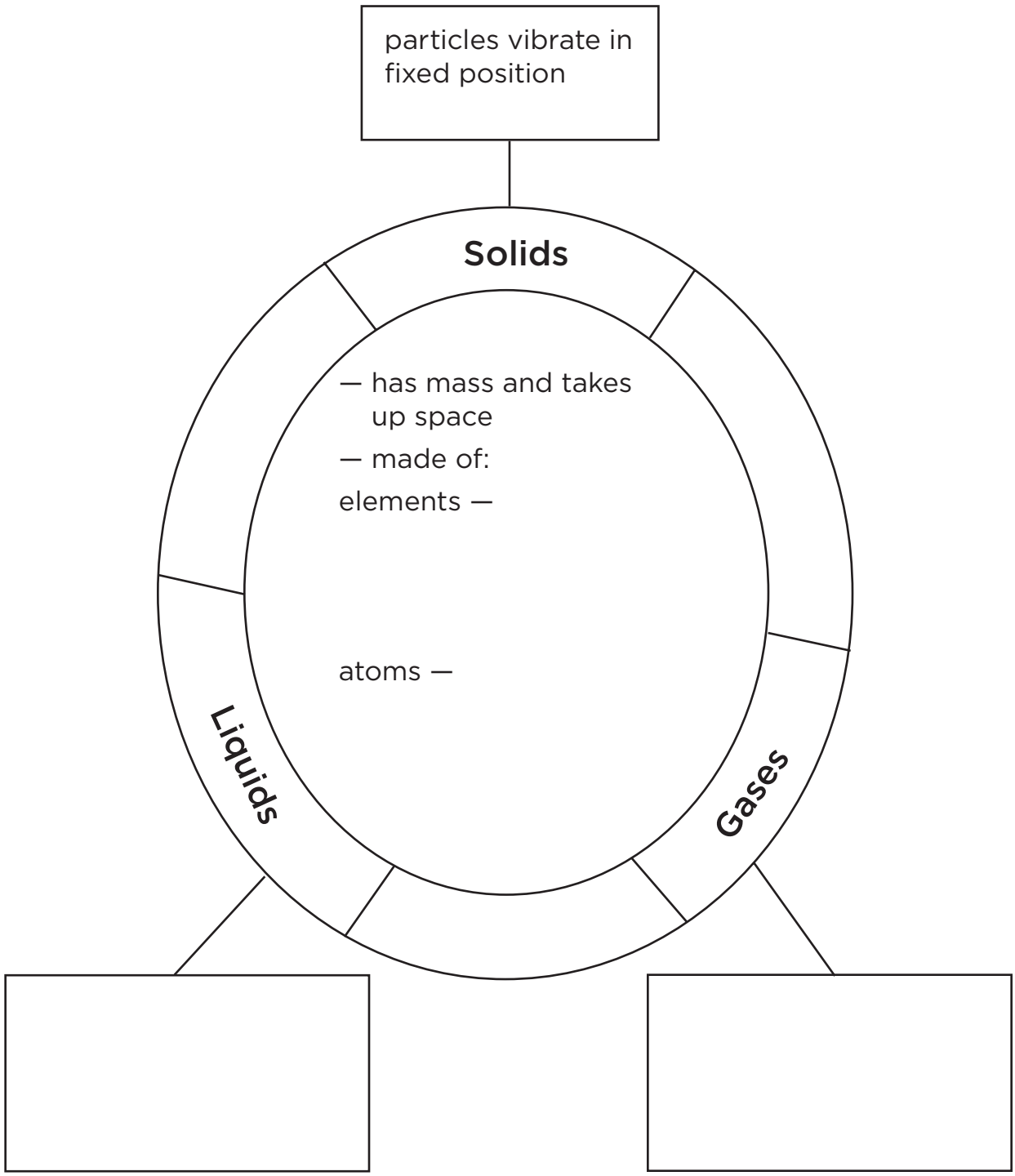

Concept Map

Types of Matter

Complete the concept map with the information you learned about the types of matter.

© Macmillan/McGraw-Hill

Name _____ Date _____

Metamorphosis

Read the Literature feature in your textbook.

Write About It

Response to Literature The famous poet Carl Sandburg is using water and ice to talk about changes in life and our ability to remember them. Why do you think he does this? Now it's your turn. What other changes in matter do you know about? Write about other changes in matter the poet could have used in his poem.

© Macmillan/McGraw-Hill

Name _____ Date _____ **Outline**

Properties of Matter

Use your textbook to help you fill in the blanks.

How can you measure amounts of matter?

1. _____ is the measure of how much space an object takes up.
2. An object sinking in water pushes an _____ volume out of the way.
3. _____ is anything that has mass and takes up space.
4. The amount of matter in an object is called its _____ .

How can mass be felt?

5. Weight is how strongly _____ pulls on an object.
6. Weight and _____ are not the same thing.
7. Volume, mass, and weight can be measured with balances, scales, or _____ .

What are the states of matter?

8. Solid, _____ , and gas are the three states of matter.
9. Particles in a _____ vibrate back and forth but stay in a relatively fixed position.
10. Particles in a liquid move _____ than those in a solid, but they stay close together.
11. Particles in a gas are in _____ motion and have lots of empty space between them.

© Macmillan/McGraw-Hill

Name _____ Date _____

How do substances change from one state to another?

12. When a substance changes from one state of matter to another, it is called a _____ .

13. The _____ is the temperature at which a substance changes from a solid to a liquid.

14. Substances also have a _____ , which is the temperature at which a liquid changes to a gas.

15. A substance can also reach its _____ , which is when a liquid changes to a solid.

16. _____ occurs when a substance changes from liquid to a gas.

17. Evaporation occurs at all temperatures, but boiling only occurs at _____ particular temperature.

18. Changes of state are _____ changes since new substances are not created.

How tightly packed are solids, liquids, and gases?

19. An object that floats in a liquid must be _____ dense than the liquid.

Summarize the Main Idea

20. What are the differences in solid, liquid, and gaseous states of matter?

_____

_____

_____

_____

_____

_____

© Macmillan/McGraw-Hill

Name _____ Date _____

Vocabulary

Properties of Matter

boiling	freezing	melting	sublimation
density	mass	phase	volume
evaporation	matter	states	weight

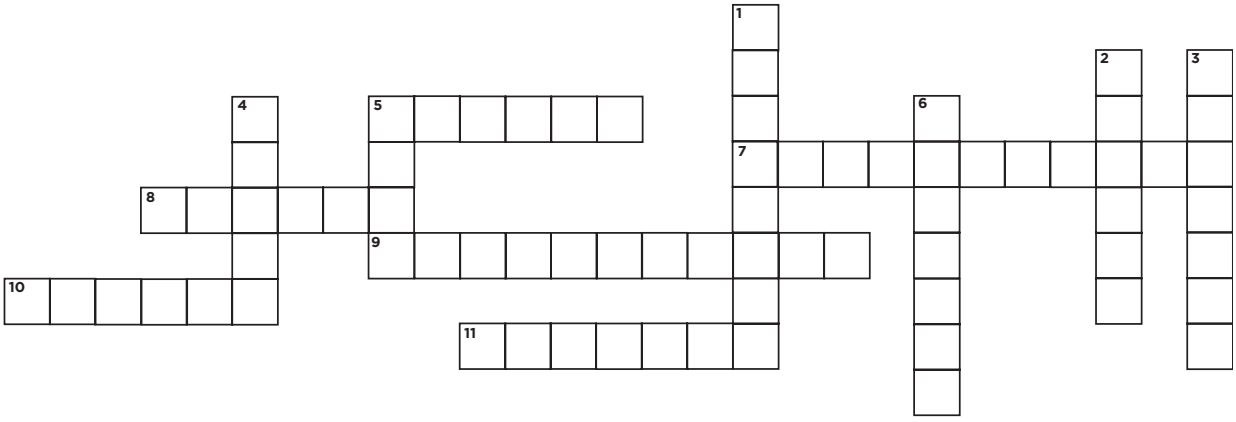

Fill in the crossword puzzle using the clues below.

Down

1. The point at which a substance changes from a liquid to a solid
2. How strongly gravity pulls on an object
3. The amount of mass for each milliliter of a substance
4. A _____ change occurs when a substance changes forms.
5. The measure of how much matter is in an object
6. The point at which a substance changes from a liquid to a gas

Across

5. Anything that has mass and takes up space
7. A direct change from liquid to gas
8. Solid, liquid, and gas are the _____ of matter.
9. A direct change from a solid to a gas
10. The amount of space an object takes up
11. Process by which a substance changes from a solid to a liquid

© Macmillan/McGraw-Hill

Cloze Test

Name _____ Date _____

Properties of Matter

density	gravity	phase change	weight
freezing	mass	physical	volume
gases	motion	solid	

Fill in the blanks.

Matter is anything that has mass and takes up space. _____ , _____ , and mass are examples of the physical properties of matter. The amount of matter in an object is called its _____ . Mass can be felt through an object's weight, which is the pull of _____ on the object. The states of matter are _____ , liquid, and gas. The _____ of the particles within matter is different. For example, particles in solids stay in place, but particles in _____ move rapidly. When matter changes from one form to another, we call it a _____ . Melting, boiling, _____ , sublimation, and evaporation are methods by which matter changes into another form. Changes of state do not make new substances, so they are _____ changes. _____ shows how tightly packed solids, liquids, and gases are. The density of an object determines if it will sink or float in a liquid.

© Macmillan/McGraw-Hill

Name _____ Date _____ **Outline**

Elements

Use your textbook to help you fill in the blanks.

What is matter made of?

1. All matter is made of _____ that combine to form molecules.
2. An atom is the _____ part of an element, with the same chemical properties as the element.
3. Matter is composed of basic building blocks called _____ .
4. When matter is broken down into its simplest parts, it forms _____ elements.
5. Each known element _____ be broken down into any simpler substances.

What are the most common elements on Earth?

6. The most common elements on Earth are oxygen, silicon, aluminum, iron, calcium, sodium, _____ , and magnesium.
7. These _____ elements make up 98% of Earth's crust.
8. The remaining 2% are hydrogen, titanium, _____ , and phosphorus.
9. However, Earth's atmosphere has a different _____ than its crust.

© Macmillan/McGraw-Hill

Name _____ Date _____

10. Only _____ elements make up nearly 100% of the air. They are nitrogen, oxygen, and argon.

11. Water is just a _____ part of our atmosphere.

What are the most common elements in living things?

12. _____ , hydrogen, and oxygen are the most common elements in plants and animals.

13. Animal bodies contain a great deal of _____ .

14. _____ of human body weight is water.

15. Water is where much of the oxygen and _____ come from in our bodies.

Summarize the Main Idea

16. What are elements, and where can they be found?

_____

_____

_____

_____

_____

_____

_____

_____

_____

_____

_____

_____

_____

© Macmillan/McGraw-Hill

Name _____ Date _____

Vocabulary

Elements

Fill in the blank with the correct word.

atom
element
matter

1. _____ is anything that has mass and takes up space.
2. An _____ is the smallest part of an element.
3. An _____ is the basic building block of matter.

Fill in the chart with the correct elements.

The Earth's Crust	The Earth's Atmosphere	Plants and Animals

Use the chart to answer the question.

4. What one common element do all three share?

_____

© Macmillan/McGraw-Hill

Cloze Test

Name _____ Date _____

Elements

animals	carbon	elements
atmosphere	common	oxygen
atom	eight	

Fill in the blanks.

All matter is made from atoms, which combine to form molecules. Matter is composed of basic building blocks called _____ . Each element is made of only one kind of _____ . Earth's crust is made up of _____ elements. However, the elements in Earth's _____ are different than those in the crust. The atmosphere is mostly made up of three elements—nitrogen, argon, and _____ . Plants and _____ are also full of elements. Plants and animals have elements in _____ . _____ , hydrogen, and oxygen are the three main elements shared by all living things. Elements can be found everywhere.

© Macmillan/McGraw-Hill

Name _____ Date _____ **Outline**

Classifying Elements

Use your textbook to help you fill in the blanks.

What are atoms and molecules?

1. _____ are made up of atoms.
2. Protons, neutrons, and electrons are in an _____ .
3. _____ and neutrons are in the nucleus of an atom.
4. _____ are outside the nucleus of an atom.
5. All atoms have the _____ number of protons and electrons.
6. The identity of an atom is determined by its number of _____ , and this is called the atomic number.
7. The _____ of an element is a measure of the mass of its atoms.

What are the properties of elements?

8. Most elements are _____ .
9. Metals are shiny when polished, can be shaped without breaking, and conduct heat and _____ .
10. An example of a metal element is _____ .
11. _____ are poor conductors of heat and electricity.
12. _____ are elements with properties of both metals and nonmetals.

© Macmillan/McGraw-Hill

Name _____ Date _____

What is the Periodic Table of Elements?

13. Dimitri Mendeleev created the _____ in 1869.

14. _____ means occurring in cycles.

15. The periodic table arranges the elements in a chart of rows and columns of _____ atomic numbers.

16. The _____ in the periodic table are called groups or families.

17. The _____ in the periodic table are called periods.

How can we see atoms?

18. Atoms are too small to see with your _____ .

19. The _____ replaces the electron and field ion microscopes.

20. The one-angstrom microscope allows scientists to see the _____ atoms.

21. Scientists can place atoms in precise locations by _____ them with the tip of a scanning tunneling microscope.

Summarize the Main Idea

22. Why is the periodic table such an important tool?

_____

_____

_____

_____

_____

© Macmillan/McGraw-Hill

Name _____ Date _____

Vocabulary

Classifying Elements

a. atom	**e.** metalloids	**i.** noble gases
b. atomic number	**f.** metals	**j.** nonmetals
c. atomic weight	**g.** molecule	**k.** periodic table
d. field ion microscope	**h.** one-angstrom microscope	

Fill in the blanks with the correct letter.

1. _____ Elements that are shiny and conduct heat

2. _____ One of the most powerful new microscopes

3. _____ Elements are composed of these

4. _____ The number of protons in the nucleus of an atom

5. _____ Elements with properties of both metals and nonmetals

6. _____ A chart listing the different elements and their properties

7. _____ Elements that are poor conductors of heat, such as bromine

8. _____ A microscope used to create the first image of an atom

9. _____ The mass of an atom

10. _____ A special family of elements that rarely takes part in chemical reactions

11. _____ Two or more atoms combined create this

© Macmillan/McGraw-Hill

Cloze Test

Name _____ Date _____

Classifying Elements

atomic number	increasing	neutrons
electrons	metalloids	nucleus
elements	microscopes	periodic table

Fill in the blanks.

All matter is made of atoms, which may combine to form molecules. Atoms contain small particles called protons, _____ , and electrons. Protons and neutrons are in the _____ , but electrons are not. All atoms have the same number of protons and _____ . The number of protons is the _____ . Elements can be classified as metals, nonmetals, and _____ . Dimitri Mendeleev created the _____ in 1869. The elements are arranged in _____ atomic numbers. The periodic table also shows how _____ are grouped. Atoms are too small to see with the eye, so special _____ are used to study them. The one-angstrom microscope is one of the most powerful microscopes, and may lead to amazing discoveries in the future.

© Macmillan/McGraw-Hill

Name _____ Date _____

Reading

Element Discovery

When Mendeleev shuffled his element cards to create the periodic table in 1869, he suspected he wasn't playing with a full deck. Many of the elements had already been discovered, but he believed others would come later.

1766 Hydrogen—The most abundant atom in nature is discovered by Henry Cavendish. In 1766, Cavendish is experimenting with materials in his lab when he isolates a gas that is flammable. He realizes that this gas might be a new element and calls it flammable air. The element later gets its name from the Greek words meaning "water forming," when another scientist discovers that water is made of hydrogen and oxygen.

1772–74 Oxygen—Scientists Joseph Priestley and Carl Wilhelm Scheele independently discover that when they heat certain compounds, a new kind of "air" or gas is given off. The new gas makes substances burn five times faster than ordinary air. The new gas is named oxygen from the Greek words meaning "acid former." That's because when oxygen combines with other elements, the compounds are usually acidic.

1868–1895 Helium—Joseph Lockyer discovers helium in 1868 by studying the Sun's spectrum with a spectroscope during a solar eclipse. He finds color lines that no element at the time was known to produce. He infers the lines must be due to a new element found only in the Sun. The element is named helium, after Helios, the Greek god of the Sun. In 1895, helium is finally found on Earth in uranium minerals.

1940 Plutonium—Scientists in Berkeley, California, create a new element by bombarding uranium with particles of deuterium, a special form of hydrogen. They name the element after the recently discovered planetary body Pluto.

1952 Einsteinium—A team of scientists find this element while studying the radioactive debris created when a hydrogen bomb explodes. They name it in honor of scientist Albert Einstein. Only a small amount of einsteinium has ever been produced, and it exists for a short time before it transforms itself into other elements.

The periodic table isn't finished. Elements are still being added to it. In the past 75 years, 26 new elements have been added to the table. That's about one element every three years! If you found a new element, what would you name it?

© Macmillan/McGraw-Hill

Name _____ Date _____

Make Inferences

- Review the information to make inferences about information not stated explicitly.
- List the details that support the inferences you make.

Write About It

Make Inferences Look at the timeline. When was hydrogen discovered? When was oxygen discovered? What can you infer about the discovery of the composition of water? Read about the discoveries of hydrogen and oxygen to find the clues you need to make an inference.

© Macmillan/McGraw-Hill

Name _____ Date _____ **Outline**

Mixtures

Use your textbook to help you fill in the blanks.

What is a mixture?

1. A _____ is a physical combination of two or more substances blended together to form new substances.
2. Mixtures are _____ combined, not chemically combined.
3. In a mixture, the parts can be mixed using _____ amounts.
4. For example, Trail Mix has the same parts, but each handful is a different _____ of those parts.
5. The _____ of a mixture are a blend of the properties from its individual parts.
6. Examples of this are iron-enriched _____ and muddy water.

What are the different types of mixtures?

7. Mixtures are _____ by comparing the sizes of particles in them.
8. In _____ mixtures, particles are big enough for us to see with our eyes. Potting soil is an example.
9. A suspension mixture may look creamy or cloudy at first, but then its parts settle into _____ .
10. Salad oil and vinegar and dusty air are examples of _____ mixtures.

© Macmillan/McGraw-Hill

Name _____ Date _____

What if all the particles are very small?

11. A _____ is a special type of mixture in which the particles of one material are scattered through another and block the passage of light without settling into layers.

12. Liquid-liquid colloids like mayonnaise are called

_____ .

13. A mixture is called a _____ if the particles are the size of atoms, or when one substance dissolves in another.

14. All solutions are _____ , which means they have the same makeup throughout.

How much solute can dissolve?

15. _____ is the greatest amount of solute that a given solvent can dissolve.

What are the parts of a solution?

16. A _____ does the dissolving.

17. A _____ gets dissolved.

How can you take mixtures apart?

18. Since mixtures are physical combinations of different substances,

they can be _____ .

Summarize the Main Idea

19. How can you tell the difference among types of mixtures?

_____

_____

_____

_____

_____

© Macmillan/McGraw-Hill

Name _____ Date _____

Vocabulary

Mixtures

colloid	homogeneous	solute	solvent
emulsion	mixture	solution	
heterogeneous	solubility	suspension	

Fill in the blanks with the correct word.

1. A _____ is a physical combination of two or more substances.
2. _____ means consisting of parts that are not the same.
3. _____ means consisting of parts that are the same.
4. A _____ is a mixture where one substance has dissolved into another substance.
5. A mixture in which the layers are too small to be seen, like whipped cream, is called a(n) _____ .
6. A liquid-liquid colloid is an _____ .
7. _____ is the greatest amount of a solute that a solvent can dissolve.
8. A _____ does the dissolving.
9. A _____ gets dissolved.
10. The particles in a _____ mixture can easily be seen.

© Macmillan/McGraw-Hill

Cloze Test

Name _____ Date _____

Mixtures

amount	separated	solute
mixture	size	solutions
physical	solubility	solvent

Fill in the blanks.

Mixtures are just about everywhere you look. A _____ is a physical combination of two or more substances blended together to form a new substance. A mixture is a _____ change, not a chemical change. The individual parts of a mixture vary in _____ . Mixtures are classified by the _____ of the particles in them. Heterogeneous mixtures, suspensions, colloids, emulsions, and _____ are types of mixtures. A solution has a _____ that does the dissolving and a _____ that gets dissolved. A certain amount of solvent can only dissolve so much solute, and this amount is called the _____ . Mixtures can be _____ since they are physical combinations of different substances.

© Macmillan/McGraw-Hill

Name _____ Date _____ **Writing**

What's in this mixture?

Read the Writing in Science feature in your textbook.

Write About It

Narrative Writing Do some research to write a report about how prospectors panned for gold during the California Gold Rush. What mixtures did prospectors have to separate? Give the steps of the process in order.

Planning and Organizing

Denise wrote the following sentences for her report. Read each group of sentences. Write MI by the sentence that states the main idea. Write SD by the sentence that contains facts, details, or examples that support the main idea.

1. Some miners came from as far away as the Sandwich Islands. _____
2. Every new gold strike drew hundreds of miners, coming from all over to stake their claim. _____
3. Others came from places up and down the West Coast. _____

Now write a main idea sentence for your report and four supporting detail sentences.

MI _____

SD _____

SD _____

SD _____

SD _____

© Macmillan/McGraw-Hill

Name _____ Date _____

Now write the first draft of your report on a separate sheet of paper. Introduce the main idea about your topic in your first paragraph. Provide facts and details to back it up. Explain the process of panning for gold in sequence. End with a concluding paragraph that summarizes your important points.

Revising and Proofreading

Here is a passage Denise wrote for her report about the California Gold Rush. Add a time-order word or phrase in each blank below to help her improve the transition.

_____ , there was so much gold that miners could pick up nuggets by hand in streams and rivers. They also used the dry-digging method, scratching the gold out of ravines and gulches.

_____ the situation changed. Miners had to turn to wet digging, or panning, to find gold. _____ miners "wet dug," or "panned," they used a pan to scoop up sand and gravel from the bottom of streams and rivers. _____ they held the pan under a running stream for a few minutes or swirled water around in it.

Now revise and proofread your report. Ask yourself:

- Have I shown sufficient research on the topic of prospecting for gold in California?
- Have I presented a main idea?
- Have I supported my main idea with sufficient facts, details, and examples about panning for gold?
- Have I adequately described the process of panning for gold?
- Have I used time-order words effectively to connect ideas?
- Have I corrected all grammar errors?
- Have I corrected all errors in spelling, capitalization, and punctuation?

© Macmillan/McGraw-Hill

Name _____ Date _____ **Outline**

Compounds

Use your textbook to help you fill in the blanks.

What changes produce new and different substances?

1. A _____ occurs when new compounds are formed.
2. The new compounds have different _____ from the original substances forming them.
3. In a chemical change, the combination of _____ changes.

What happens when different elements combine chemically?

4. _____ are formed by a combination of two or more elements.
5. Compounds are only formed and broken apart by _____ .
6. The compositions of mixtures vary, but compounds have a _____ composition.

How are compounds represented?

7. _____ name compounds and give them a chemical formula.
8. A _____ uses symbols to show what elements have combined to form a compound.
9. The formula contains numbers called _____ .
10. The subscripts indicate the _____ of which atoms have combined.

© Macmillan/McGraw-Hill

Name _____ Date _____

How can you identify compounds and elements?

11. Changes in the way atoms are _____ together occur when compounds form.

12. Every compound has a unique set of properties that _____ it.

13. Scientists use _____ and other instruments to identify compounds and their elements.

14. Elements in the compound are heated until they _____ .

15. The _____ of the flame identifies the elements in the compound.

How can compounds be put to use?

16. _____ that make our lives easier are produced from compounds.

17. Products from _____ are examples of this.

18. Compounds made from hydrogen and carbon are called _____ .

19. _____ are hydrocarbons that have been chemically changed into familiar plastic and rubber materials.

Summarize the Main Idea

20. Explain how a compound is different from a mixture.

_____

_____

_____

_____

_____

© Macmillan/McGraw-Hill

Name _____ Date _____

Vocabulary

Compounds

a. chemical change	**d.** hydrocarbons	**g.** subscripts
b. chemical formula	**e.** molecules	
c. compounds	**f.** polymers	

Match the correct letter with the description.

1. _____ This creates a new compound.

2. _____ The ratio of elements in a compound.

3. _____ The numbers in a chemical formula.

4. _____ The products of hydrogen and carbon.

5. _____ Familiar plastic and rubber materials composed of hydrocarbons.

6. _____ The combination of two or more atoms.

7. _____ These are formed by chemical changes.

© Macmillan/McGraw-Hill

Cloze Test Name _____ Date _____

Compounds

chemical formula	crude oil	molecules
compounds	heated	products
constant	mass spectrometers	subscripts

Fill in the blanks.

A chemical change creates a new substance through the combination of atoms. _____ are formed by chemical changes. A compound has a _____ composition unlike the varying composition of mixtures. Chemists name compounds, and give them a _____ . A chemical formula uses element symbols and _____ to indicate the number and type of atoms combined in the substance. Scientists use _____ and other instruments to identify compounds. Elements in the compound can be _____ until they glow a characteristic color. Many _____ come from compounds. For example, gasoline and kerosene come from _____ . Chemists can now custom design _____ , which help create medicines. Compounds like hydrocarbons make our lives easier.

© Macmillan/McGraw-Hill

Name _____ Date _____

CHAPTER LEVEL
Vocabulary

Types of Matter

Choose the letter of the best answer.

1. What are elements made of?

a. atoms **b.** electrons **c.** molecules **d.** protons

2. The amount of matter in an object is called its

a. density **b.** mass **c.** volume **d.** weight

3. A physical combination blending two or more substances is called a(n)

a. element **b.** emulsion **c.** mixture **d.** suspension

4. Two or more elements combine chemically to form a(n)

a. colloid **b.** compound **c.** mixture **d.** solution

5. Solid, liquid, and gas are

a. boiling points **c.** particles

b. freezing points **d.** states of matter

6. The amount of space that an object takes up is its

a. density **b.** mass **c.** size **d.** volume

7. The greatest amount of solute that can dissolve in a solvent is its

a. density **b.** solution **c.** solubility **d.** suspension

8. A particle that contains more than one atom joined together is a(n)

a. compound **b.** matter **c.** molecule **d.** suspension

9. The amount of mass for a given volume of a substance is its

a. density **b.** mass **c.** volume **d.** weight

© Macmillan/McGraw-Hill

Name _____ Date _____

Choose the letter of the best answer.

10. What is anything that has mass and takes up space?

a. atom **b.** compound **c.** element **d.** matter

11. A compound is formed by a(n)

a. chemical change **c.** mixture
b. emulsion **d.** solution

12. What do we call the temperature that a liquid changes into a gas?

a. boiling point **c.** freezing point
b. evaporation point **d.** melting point

13. One substance dissolves into another substance to form a

a. colloid **b.** compound **c.** mixture **d.** solution

14. The strength with which gravity pulls on an object is its

a. density **b.** mass **c.** volume **d.** weight

15. Elements in what group are poor conductors of heat and electricity?

a. compounds **b.** metals **c.** metalloids **d.** nonmetals

16. Elements that rarely take part in chemical reactions are the

a. halogens **c.** nonmetals
b. metalloids **d.** noble gases

17. Colloids formed by mixing two liquids are

a. emulsions **b.** mixtures **c.** solutes **d.** solvents

18. Direct change from solid to gas is called

a. boiling **b.** evaporation **c.** freezing **d.** sublimation

© Macmillan/McGraw-Hill

Name _____ Date _____

CHAPTER LEVEL

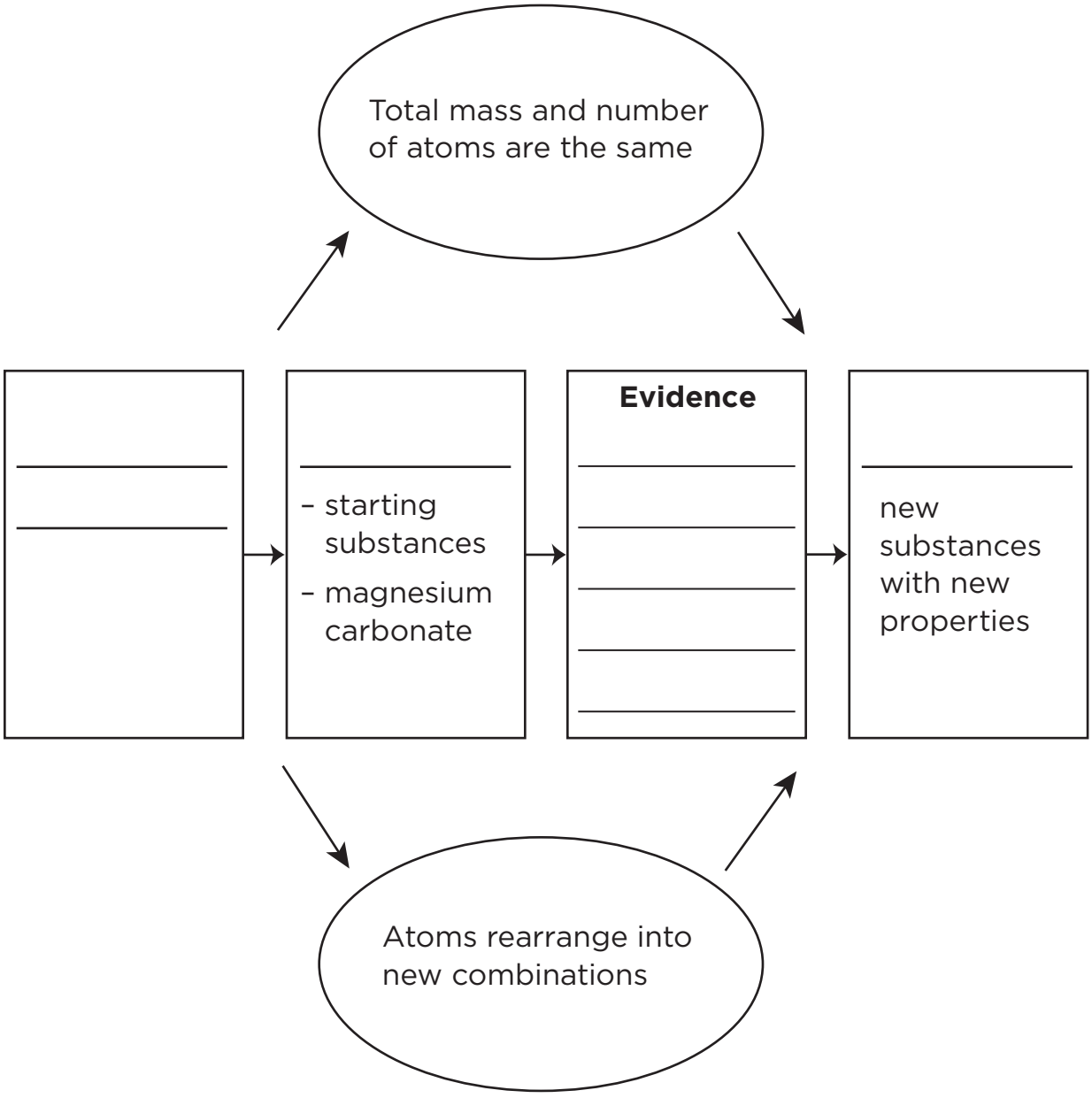

Concept Map

Changes in Matter

Complete the concept map with the information you learned about the Solar System.

© Macmillan/McGraw-Hill

Name _____ Date _____

The Grizzly Man

Read the Literature feature in your textbook.

Write About It

Response to Literature The article describes a suit designed to withstand bear attacks. If you were an inventor, what kind of suit would you invent? Write a fictional narrative describing your suit and its uses.

© Macmillan/McGraw-Hill

Name _____ Date _____ **Outline**

Chemical Reactions

Use your textbook to help you fill in the blanks.

What are chemical changes?

1. Another name for a chemical change is a chemical _____ .
2. In this process, a starting substance chemically changes into a new _____ .
3. The starting substance is called the _____ .
4. The new substance created is called the _____ .
5. Chemists may say that reactants _____ products.
6. The total mass of the reactants always _____ the total mass of the products.
7. Since the numbers of atoms stay the same in a chemical reaction, it means that the atoms _____ into new combinations.
8. _____ is a type of chemical reaction.

What are the most reactive elements?

9. _____ elements are much more likely to take part in chemical reactions because they have a high reactivity.
10. _____ means that they react easily with other elements.
11. The most reactive family of metals are the _____ metals like lithium and potassium.

© Macmillan/McGraw-Hill

Name _____ Date _____

12. The most reactive nonmetals are in the _____ family, like fluorine and chlorine.

13. When reactive elements combine, they give off heat and _____ .

What are signs of a chemical change?

14. A precipitate is a solid formed after _____ are mixed.

15. One sign of a chemical change is a(n) _____ being produced, indicated by the release of bubbles.

16. _____ increase is another sign of a chemical change that releases energy.

17. A change in _____ can also indicate a chemical reaction, as when metal tarnishes.

How can chemical reactions be used?

18. Cooking and _____ are examples of chemical reactions.

19. Chemical _____ supply most needs for energy.

Summarize the Main Idea

20. What occurs in a chemical reaction and why are chemical reactions important?

_____

_____

_____

_____

_____

_____

© Macmillan/McGraw-Hill

Name _____ Date _____

Vocabulary

Chemical Reactions

a. alkali metals	**d.** photosynthesis	**g.** reactant
b. chemical reaction	**e.** precipitate	**h.** reactivity
c. halogens	**f.** product	

Match the correct term with the statement that best describes it.

1. _____ A solid that forms during a chemical reaction when solutions are mixed.

2. _____ The family of nonmetal elements with high reactivity, like fluorine.

3. _____ The ability of metals to react easily with one another.

4. _____ Another name for a chemical change.

5. _____ The most reactive family of metals.

6. _____ The new substance created in a chemical reaction.

7. _____ The starting substance in a chemical reaction.

8. _____ A common chemical reaction in plants.

© Macmillan/McGraw-Hill

Cloze Test

Name _____ Date _____

Chemical Reactions

atoms	products	reactivity	respiration
bakes	halogens	rearrange	
plastics	chemical	chemically	

Fill in the blanks.

Chemical changes are called chemical reactions. In chemical reactions, substances _____ change into new substances. Another way to say this is that reactants yield _____ . The numbers of _____ stays the same in a chemical reaction, they just _____ into new combinations. Photosynthesis and _____ are examples of chemical reactions. Metallic elements are common in chemical reactions because they have a high _____ . Alkali metals are the most reactive metals and _____ are the most reactive nonmetals. The release of a gas, formation of a precipitate, or a change in color are common indications of a _____ reaction. Chemical reactions occur in the kitchen when one cooks or _____ . Clothes, _____ , and fuels are created by chemical reactions. These reactions are a part of everyday life.

© Macmillan/McGraw-Hill

Name _____ Date _____ **Outline**

Metals and Alloys

Use your textbook to help you fill in the blanks.

What are metals?

1. Metals such as gold, copper, and silver make up _____ of the periodic table.
2. Metals are good _____ of heat and electricity.
3. Mercury and bromine are two elements that are _____ at room temperature.
4. The most abundant metal is _____ .
5. Because it was used thousands of years ago and is also used today to make pipes, _____ is the oldest metal in use.
6. Metals are useful for many purposes because of their wide range of _____ points.
7. Metals with _____ melting points like titanium are useful because they can withstand high temperatures.
8. Since _____ has the highest melting point of any metal, it is used to make the filaments in light bulbs.

What do metals have in common?

9. Metals have good electrical _____ because electricity flows through metals easily.
10. Nonmetals like wood are good _____ because they resist the flow of electricity.
11. Electricity sent through wires must be covered by insulators or the energy would get lost into the surroundings as _____ .

© Macmillan/McGraw-Hill

Name _____ Date _____

12. Metals are also good _____ conductors, which means heat flows readily through them.

How hard are metals?

13. Metals share the ability to be pressed or pulled into shape without _____ or breaking.

14. Any metal that can be rolled or pounded into flat sheets is _____ .

15. _____ is a property of metals that means it can be drawn into strands of wire.

16. As metals get harder, they get more brittle and are more likely to _____ .

What are metal compounds and mixtures?

17. _____ occurs when a metal reacts chemically to form a new compound.

18. _____ are formed when two metals, or a metal and nonmetal, are combined.

19. Alloys are used to harden metals, fight corrosion, improve sound quality and make tools _____ .

Summarize the Main Idea

20. Why are metals and alloys used in so many materials?

_____

_____

_____

_____

_____

_____

© Macmillan/McGraw-Hill

Name _____ Date _____

Vocabulary

Metals and Alloys

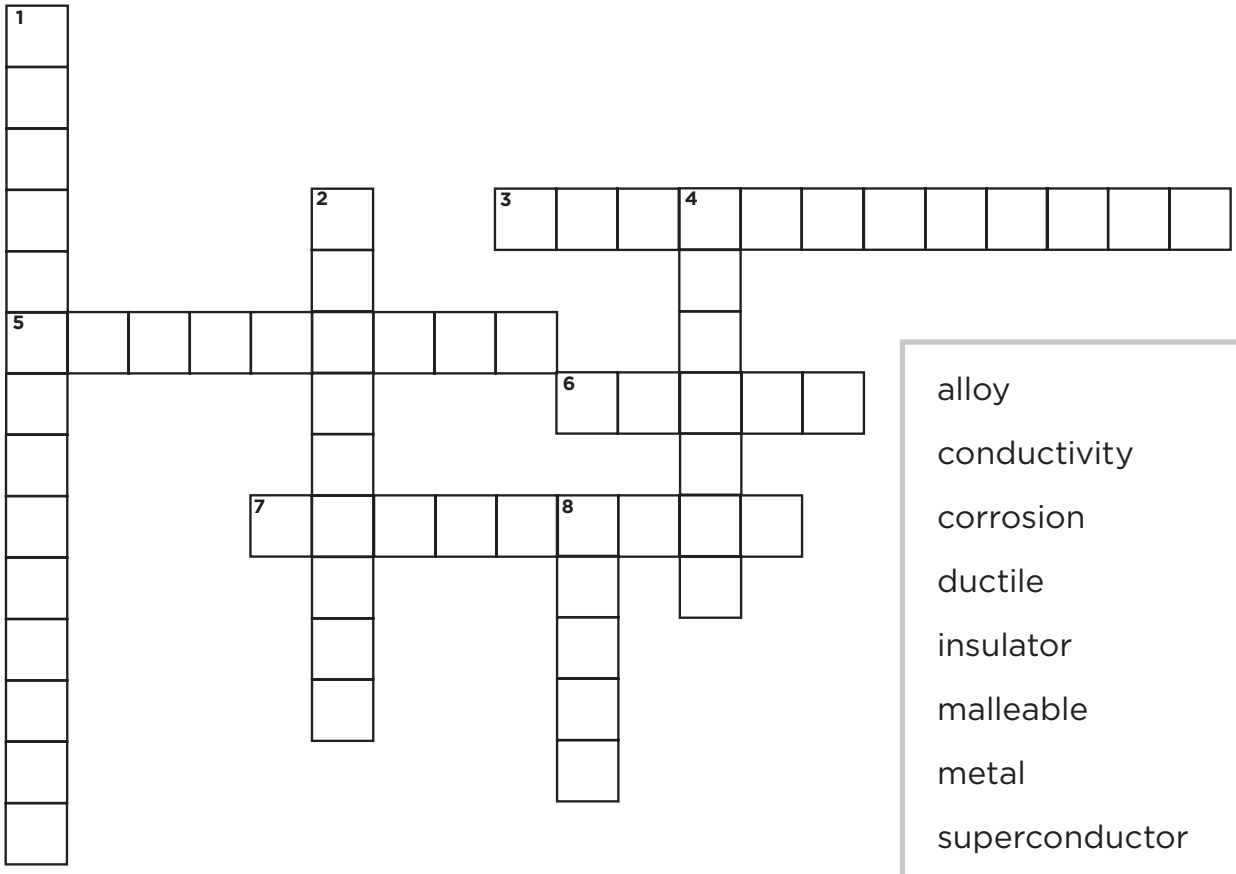

Use the clues to fill in the crossword puzzle.

alloy
conductivity
corrosion
ductile
insulator
malleable
metal
superconductor

Down

1. A material that loses its resistance to electrical flow at very cold temperatures
2. Something that does not allow electricity to flow easily
4. Property of metal that can be drawn out into strands of wire
8. A mixture of metals, or metals and nonmetals

Across

3. The ability of metals to allow electricity to flow easily
5. The gradual eating away of a metal
6. Good conductors of heat and electricity
7. Property of a metal that can be rolled or pounded into flat sheets

© Macmillan/McGraw-Hill

Cloze Test

Name _____ Date _____

Metals and Alloys

alloys	denting	insulators	shiny
conductors	electricity	melting	strengthen
corrode	high	pressed	thermal

Fill in the blanks.

Three-fourths of the elements in the periodic table are metals. Metals are good _____ of heat and electricity. Metals like gold and aluminum appear _____ when polished. Metals have a wide range of _____ points, which makes them useful for many purposes. Metals with _____ melting points are useful in spacecrafts and aircrafts because they won't melt under intense heat. All metals let _____ flow through them easily. Nonmetals such as wood and glass serve as electrical _____ . The same properties that make metals good electrical conductors also make them good _____ conductors. Metals can be _____ or pulled into shape. The hardness of a metal is measured by _____ it. Metals can _____ , which causes them to be eaten away. _____ are made by mixing metals or metals and nonmetals together. Alloys _____ metals and help prevent corrosion.

© Macmillan/McGraw-Hill

Name _____ Date _____ **Outline**

Salts

Use your textbook to help you fill in the blanks.

What is a salt?

1. A _____ is a compound made of a metal and a nonmetal.
2. Salts consist of atomic particles that have an _____ charge.
3. The metallic atoms have a positive charge, while the nonmetallic atoms have a _____ charge.
4. The strong _____ of positive and negative particles is what holds a salt together.
5. Salts have _____ melting points.
6. Since salt is made of _____ and nonmetal elements, it also conducts electricity well.

What are acids and bases?

7. An _____ is a substance that tastes sour and turns blue litmus red.
8. Acid formulas usually start with _____ because they have hydrogen atoms combined with other atoms in their molecules.
9. Acids can be used to form _____ .
10. A _____ is a substance that tastes bitter and turns red litmus paper blue.
11. Bases feel _____ like soap, but they can also burn your skin.

© Macmillan/McGraw-Hill

Name _____ Date _____

12. When bases react chemically with acids, they form salts and _____ .

13. When an acid and a base combine to form a salt and water, it is called _____ .

Are all acids and bases equally strong?

14. The strength of an acidic solution is called its _____ .

15. The strength of a base solution is called its _____ .

16. The _____ measures the strength of acids and bases by measuring the amount of charged hydrogen particles.

How do we use salts?

17. Salts have been considered precious since ancient times, and today are used to _____ and season foods.

18. Some salts are compounds of _____ metals, and contact with these salts is dangerous and should be avoided.

What is table salt really?

19. Table salt is _____ mixed with other compounds.

Summarize the Main Idea

20. Why do salts have the ability to conduct electricity?

_____

_____

_____

_____

© Macmillan/McGraw-Hill

Name _____ Date _____

Vocabulary

Salts

a. acid	**d.** base	**g.** pH scale
b. acidity	**e.** indicators	**h.** salt
c. alkalinity	**f.** neutralization reaction	

Match the correct term to its description.

1. _____ A substance that tastes bitter and has a pH between 7 and 14.

2. _____ The strength of a basic solution.

3. _____ This is used to measure the strength of an acid or base.

4. _____ The reaction that occurs when an acid and a base combine to form a salt and water.

5. _____ A substance that tastes sour and has a pH between 0 and 7.

6. _____ The strength of an acidic solution.

7. _____ A compound of metallic and nonmetallic elements.

8. _____ These change colors to identify substances.

© Macmillan/McGraw-Hill

Name _____ Date _____

Salts

acids	conductors	neutralization
ancient	pH scale	salts
charges	nonmetallic	water

Fill in the blanks.

Salts are compounds made of metallic and nonmetallic elements. _____ are composed of metallic elements that have positive charges, and _____ elements that have negative charges. These _____ hold a salt together. Because salts are made of charged particles, they are _____ of electricity. _____ and bases can also be used to form salts. Bases react chemically with acids to form salts and _____ . This is called _____ because water is formed. The strength of acids and bases is measured on the _____ . Salts have been used since _____ times. Salts are used today for purposes such as preserving and seasoning food and even de-icing a plane.

© Macmillan/McGraw-Hill

Name _____ Date _____

Reading

Meet Christina Elson

Christina Elson is a scientist at the American Museum of Natural History. She studies how salt was used by the ancient Aztec culture.

From the 12th to 16th centuries, the Aztecs lived in the area that is now Mexico. This area was very rich in salt, which is a natural mineral resource that is mined from the ground. Christina studies a region in Mexico where salt was obtained from deposits around a dried lake bed. The Aztecs turned these deposits into different kinds of salt. First, they collected the salty soils by scraping and digging them out of the ground. Then they filtered water through the soils to dissolve out the salts into big pots. The final step required boiling the salt solution so the water evaporated away. The salt remained behind in the form of crystals.

Aztecs used salt for much more than a cooking spice. In one Aztec town, Christina found thousands of ceramic fragments, pieces of clay pots that were used to transport salt for sale or trade. She also found that salt was used to dye cloth. Colorfully dyed cotton cloth was a valuable product because it was greatly desired by the Aztec nobles. Aztec women learned to spin cloth at an early age. The cloth was dyed with pigment in a hot watery dye-bath. When salt was added to the dye-bath, it helped the pigment "stick" to the cloth. The salt combined with the color pigment to make a compound that could not be dissolved in water.

Salt was important to many other ancient cultures, and continues to be important today. Salt can be used to preserve food so it can be stored for a long time without refrigeration; to prepare and preserve animal skins for clothing; and to make soap. Salt's value stems from its usefulness, durability, and portability.

© Macmillan/McGraw-Hill

Name _____ Date _____

Draw Conclusions

- Use information in the text and background knowledge.
- Support your conclusions with information found in the text.

Write About It

Draw Conclusions

1. How did the Aztecs change a mineral resource into a finished product?

_____

_____

_____

_____

_____

_____

2. What would happen to the colors in Aztec cloth when washed if salt was not part of the dye-bath?

_____

_____

_____

_____

_____

© Macmillan/McGraw-Hill

Name _____ Date _____ **Writing**

Clean Up

Read the Writing in Science feature in your textbook.

Write About It

Explanatory Writing Do research online to find other products that come from the reaction of an acid and a base. Choose one of those products and write out instructions to make it. Explain clearly what the finished product will look like and do.

Planning and Organizing

Alicia planned to write instructions for how to model an erupting volcano. Organize the steps she wrote from 1 to 4, with 4 being the last step.

A. Gather all your ingredients and equipment. _____

B. Finally, pour the vinegar mixture into the bottle of sodium carbonate. _____

C. Then prepare your base. Use the funnel to pour sodium carbonate into a small plastic bottle. Fill the bottle to the halfway point. _____

D. Pour the vinegar into a measuring cup. Add a few drops of the red food coloring to the vinegar and stir. _____

Write the purpose of your instructions, then write five steps in sequence.

I plan to write instructions to make _____

1. _____

2. _____

3. _____

4. _____

5. _____

© Macmillan/McGraw-Hill

Name _____ Date _____

Now write the first draft of your instructions on a separate sheet of paper. Begin with a paragraph that explains the purpose of the instructions and tells what the finished product will look like. Then write the list of materials needed. Arrange the steps in sequence. End with a paragraph that explains the chemical reaction.

Revising and Proofreading

Here are some sentences that Alicia wrote for her instructions. Each sentence contains a grammatical error. Find the error and correct it. Write the corrected sentence on the lines.

1. Pour the vinegar into the sodium carbonate and watch the liquid raise.

   _____

2. A real volcano erupt when the pressure builds up.

   _____

3. This demonstration will shown what an erupting volcano looks like.

   _____

4. A chemical reaction occurs when a base was combined with an acid.

   _____

5. Sit the bottle in the middle of the pile of gravel.

   _____

Now revise and proofread your instructions. Ask yourself:

- Have I described what the finished product looks like and does?
- Have I listed the materials needed?
- Have I provided step-by-step instructions in time order?
- Have I given clear details that are easy to follow?
- Have I corrected all grammar errors?

© Macmillan/McGraw-Hill

Name _____ Date _____

CHAPTER LEVEL
Vocabulary

Changes in Matter

Choose the letter of the best answer.

1. At very cold temperatures, what loses all resistance to the flow of electricity?

a. conductors
b. insulators
c. superconductors
d. superinsulators

2. New compounds made during chemical reactions are

a. malleable. **b.** products. **c.** reactants. **d.** reactions.

3. About three-fourths of the elements on the Periodic Table are

a. alloys. **b.** compounds. **c.** metals. **d.** metalloids.

4. What occurs when bases react with acids to make salts and water?

a. double replacement reaction
b. exothermic reaction
c. neutralization reaction
d. single replacement reaction

5. A mixture of two or more metals is a(n)

a. alloy. **b.** ductile. **c.** malleable. **d.** reaction.

6. What may be used to identify an acid or a base?

a. alkaline **b.** indicator **c.** salt **d.** reactant

7. What property allows electricity to pass easily through metals?

a. conductivity **b.** corrosiveness **c.** ductility **d.** malleability

8. The strength of a basic solution is called its

a. acidity.
b. alkalinity.
c. conductivity.
d. concentration.

© Macmillan/McGraw-Hill

Name _____ Date _____

Choose the letter of the best answer.

9. Any metal that can be drawn into strands of wire is said to be

a. compliant. **b.** ductile. **c.** malleable. **d.** yielding.

10. A solid that forms in a solution during a chemical reaction is a(n)

a. acid. **b.** alkaline. **c.** base. **d.** precipitate.

11. Elements that easily take part in chemical reactions have a high

a. atomic mass. **c.** productivity.

b. atomic number. **d.** reactivity.

12. What process occurs when metals combine chemically with nonmetals?

a. adaptation **b.** corrosion **c.** ductility **d.** reactivity

13. Any metal that can be rolled or pounded into thin sheets is said to be

a. compliant. **b.** ductile. **c.** elastic. **d.** malleable.

14. A substance that tastes sour and turns litmus paper red is a(n)

a. acid. **b.** base. **c.** indicator. **d.** pH.

15. Starting substances in a chemical reaction are called

a. alkaline. **b.** basic. **c.** products. **d.** reactants.

16. Substances that resist the flow of electricity are

a. conductors. **b.** ductile. **c.** insulators. **d.** malleable.

17. A substance that tastes bitter and turns litmus paper blue is a(n)

a. acid. **b.** base. **c.** indicator. **d.** pH.

© Macmillan/McGraw-Hill