Use with Chapter 27
Section 27.2

Theories of the Moon's Formation

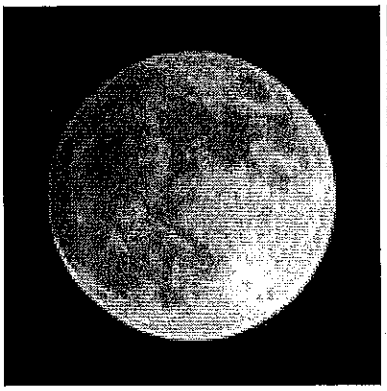

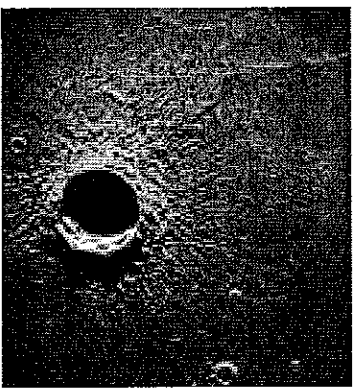

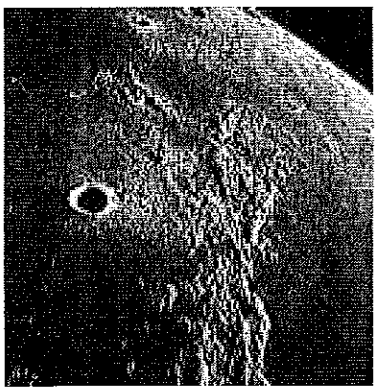

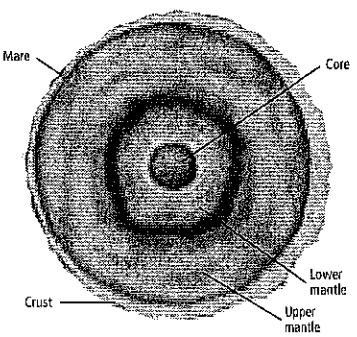

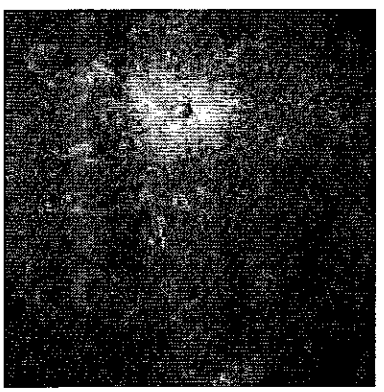

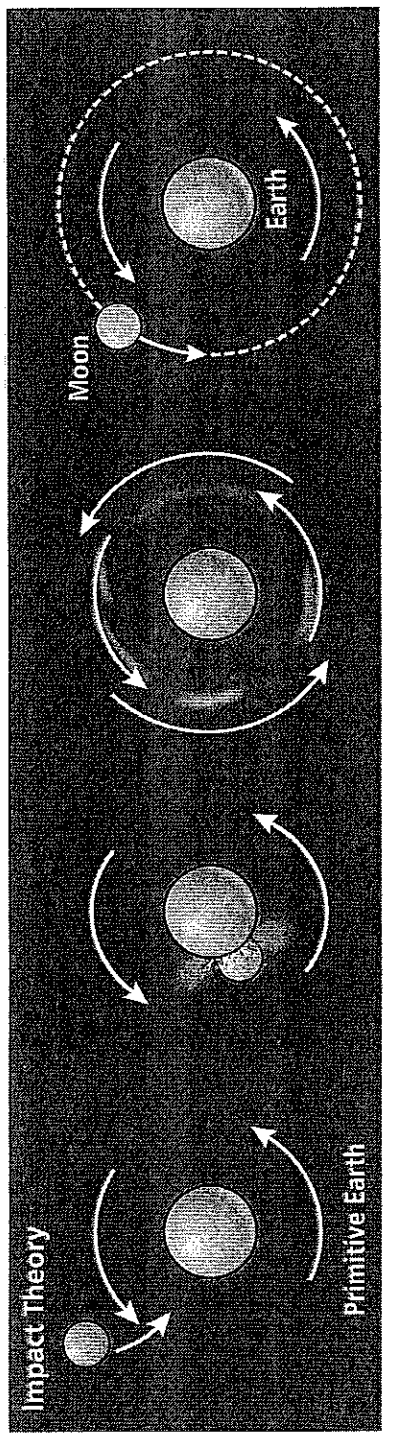

Copyright © Glencoe/McGraw-Hill, a division of The McGraw-Hill Companies, Inc.

Name Class Date

WORKSHEET 84 TEACHING TRANSPARENCY

Use with Chapter 27
Section 27.2

Theories of the Moon's Formation

1. Discuss the processes on the moon that created the maria, highlands, and rilles.

2. Describe the connection between rays and ejecta.

3. Compare the layers of the Moon's interior with Earth's layers.

4. Describe the impact theory for the Moon's formation.

5. Describe the reason for the Moon's cratered surface.

Copyright © Glencoe/McGraw-Hill, a division of The McGraw-Hill Companies, Inc.